Name _____

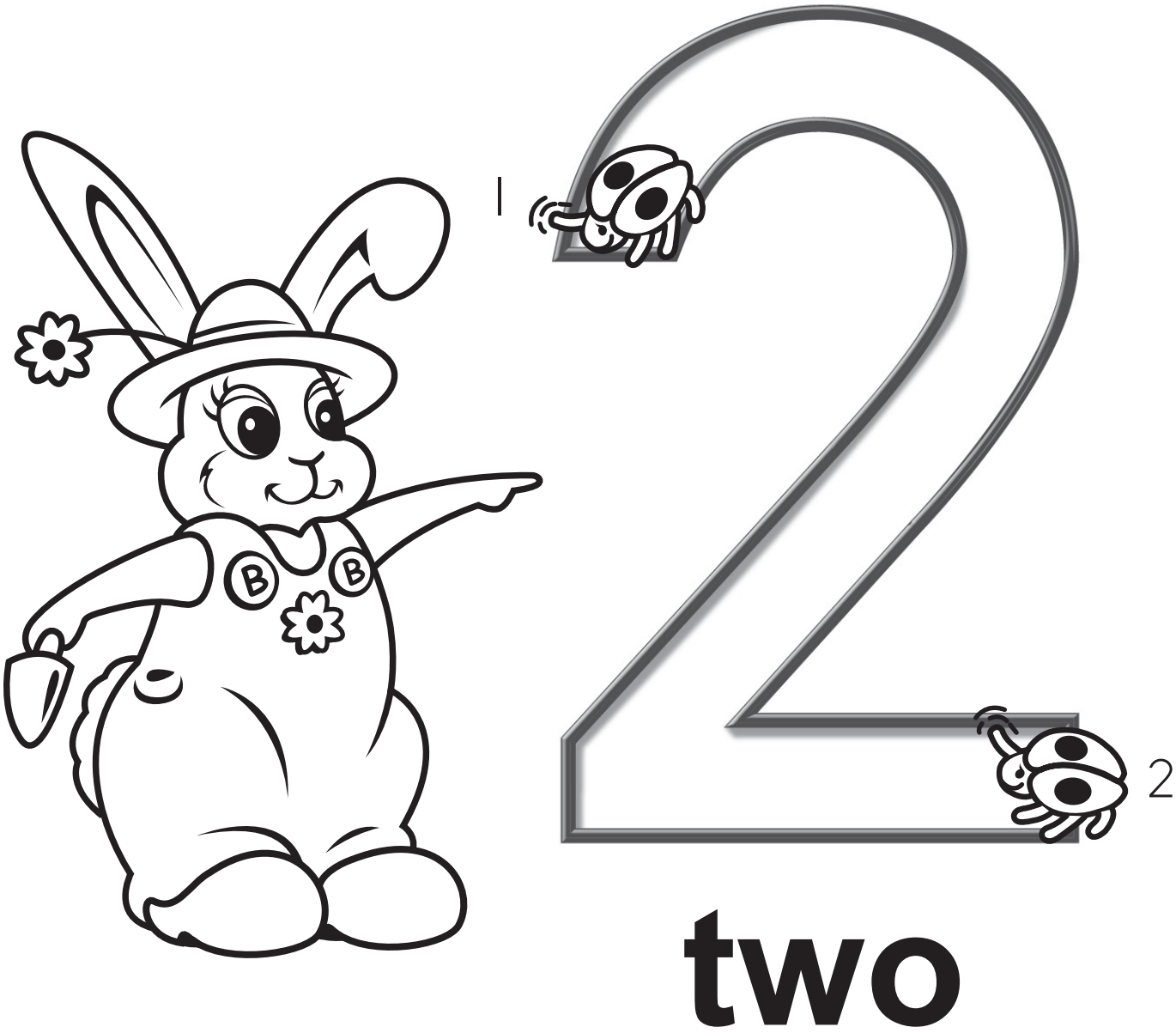

Help BunniBunny place **two** counters on the number 2. Place them on the ladybugs in the correct order. Remove the counters. How many ladybugs are on the number 2? Touch and count the ladybug TouchPoints on the number 2 in the correct order. In the box below, point to the number 2. Now find the number 1.

1 2 3 4 5 6 7 8 9

Reproducible

Name _____

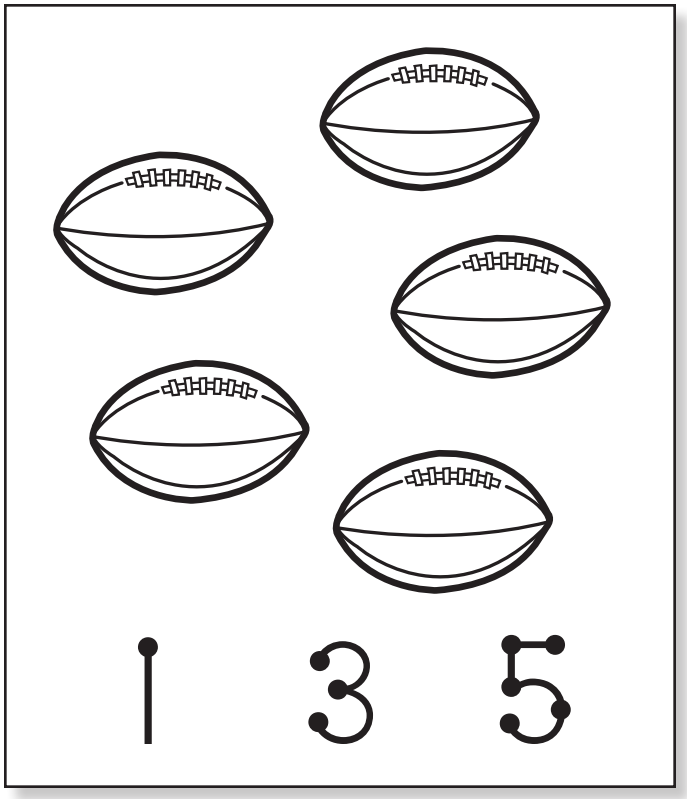

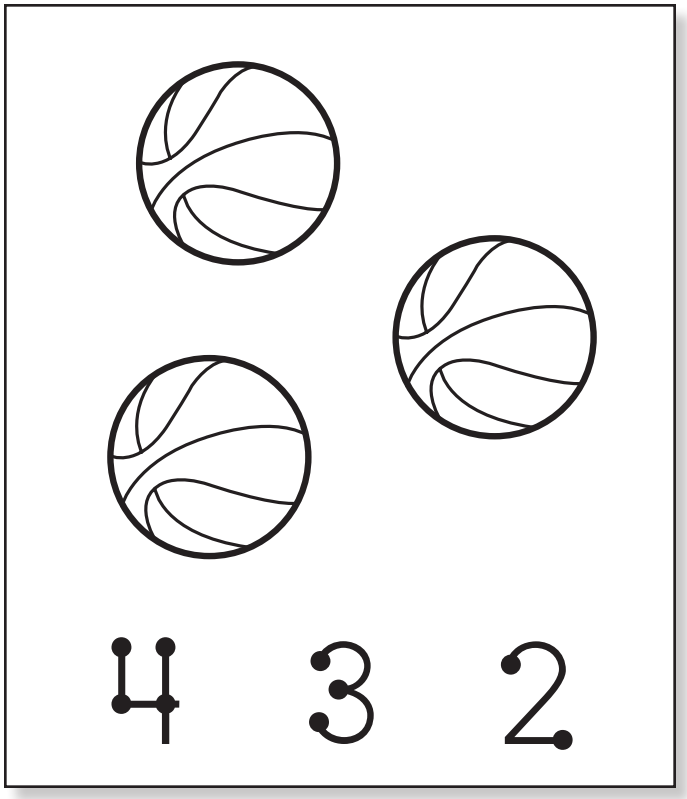

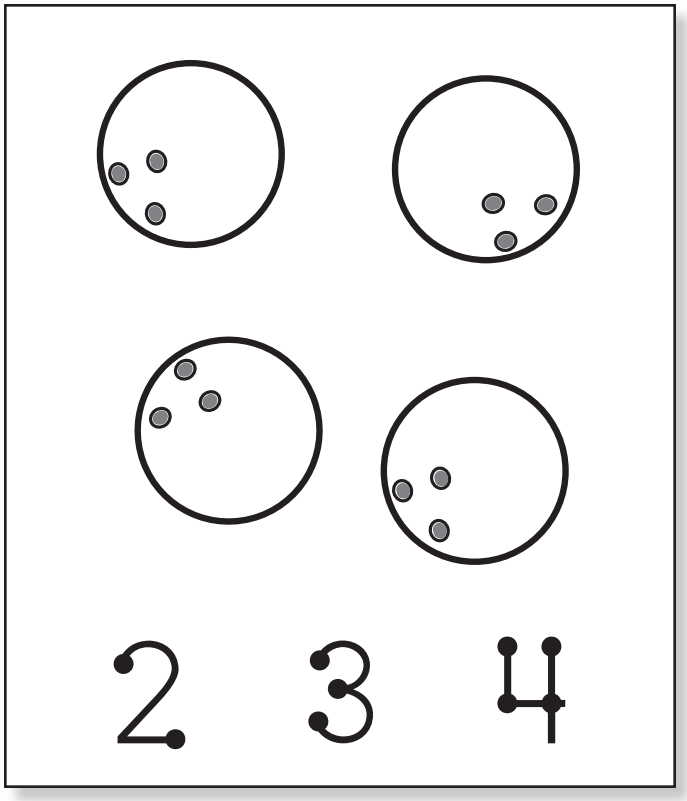

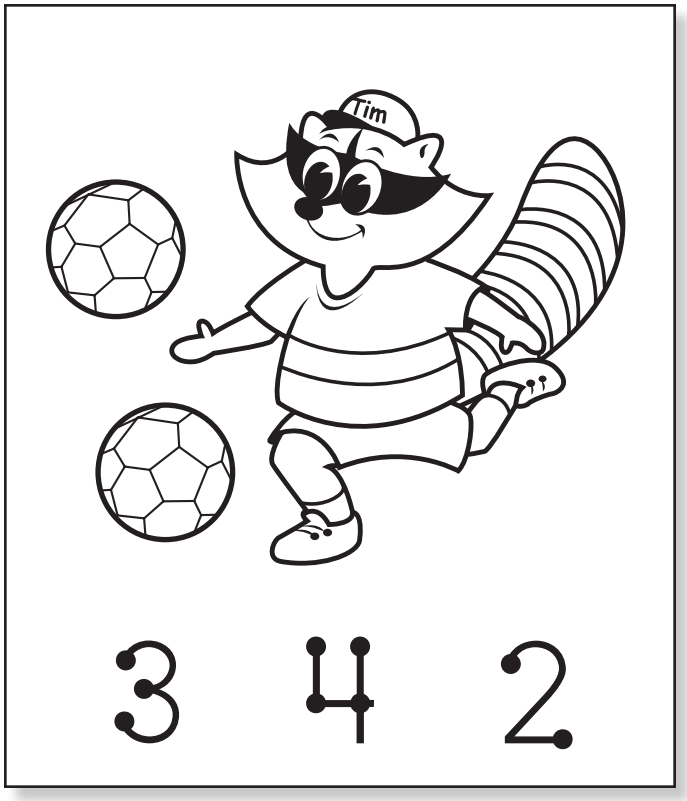

Count the balls in each box. Put a counter on the number that shows **how many**.

Reproducible

Name _____

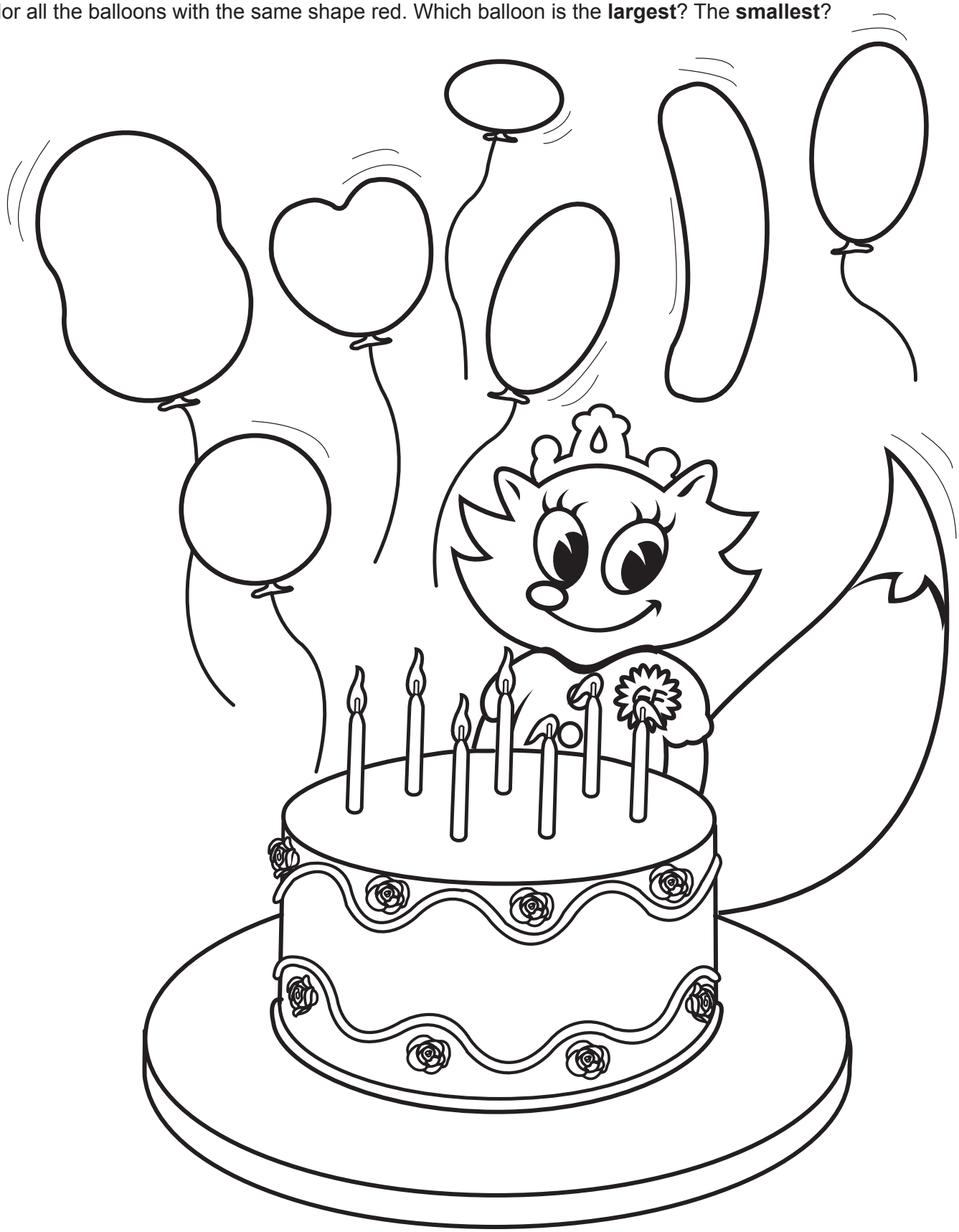

GoldiFox is having a birthday! Count the candles to find out how old she is. Now count the balloons. Then color all the balloons with the same shape red. Which balloon is the **largest**? The **smallest**?

Reproducible

Name _____

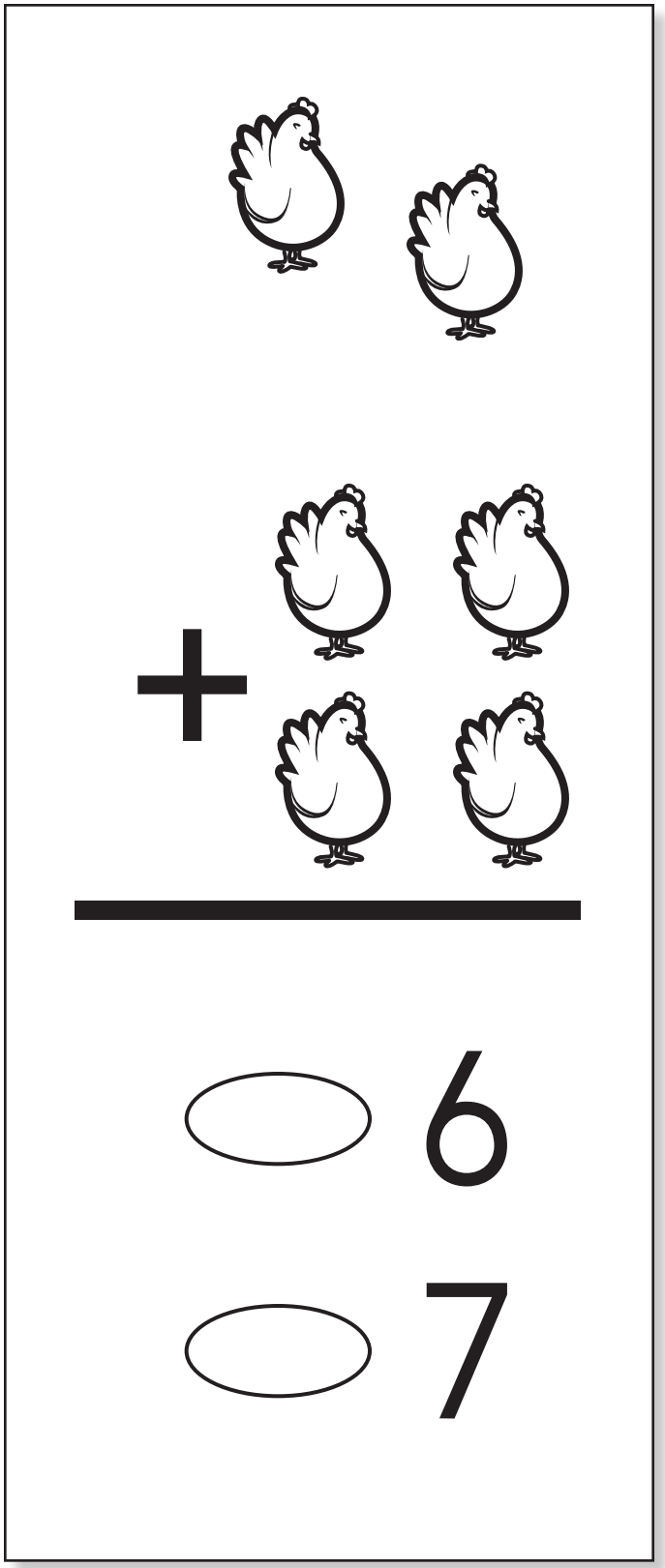

Count the hens in the first box. Put a counter on the bubble next to the correct answer.

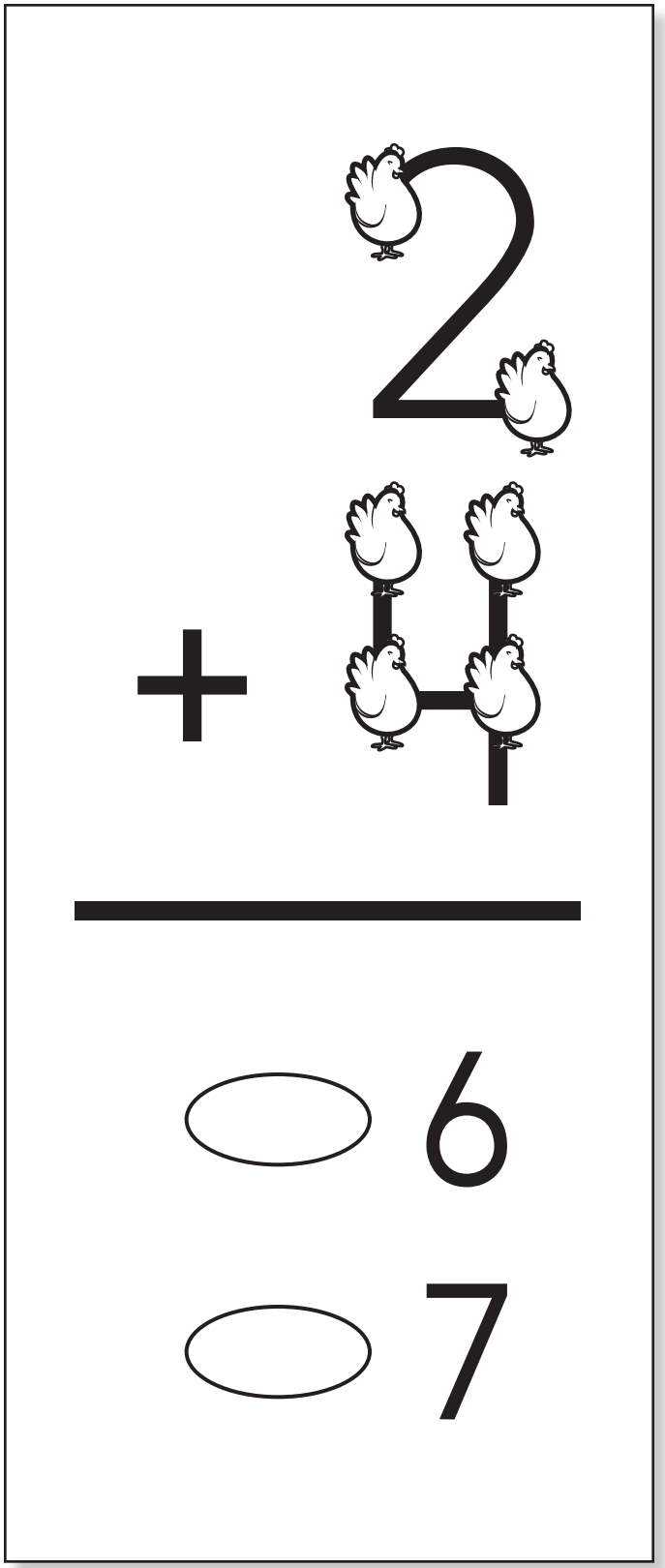

Then count the hens on the numbers. Place a counter on the bubble next to the correct answer.

Reproducible

Name _____

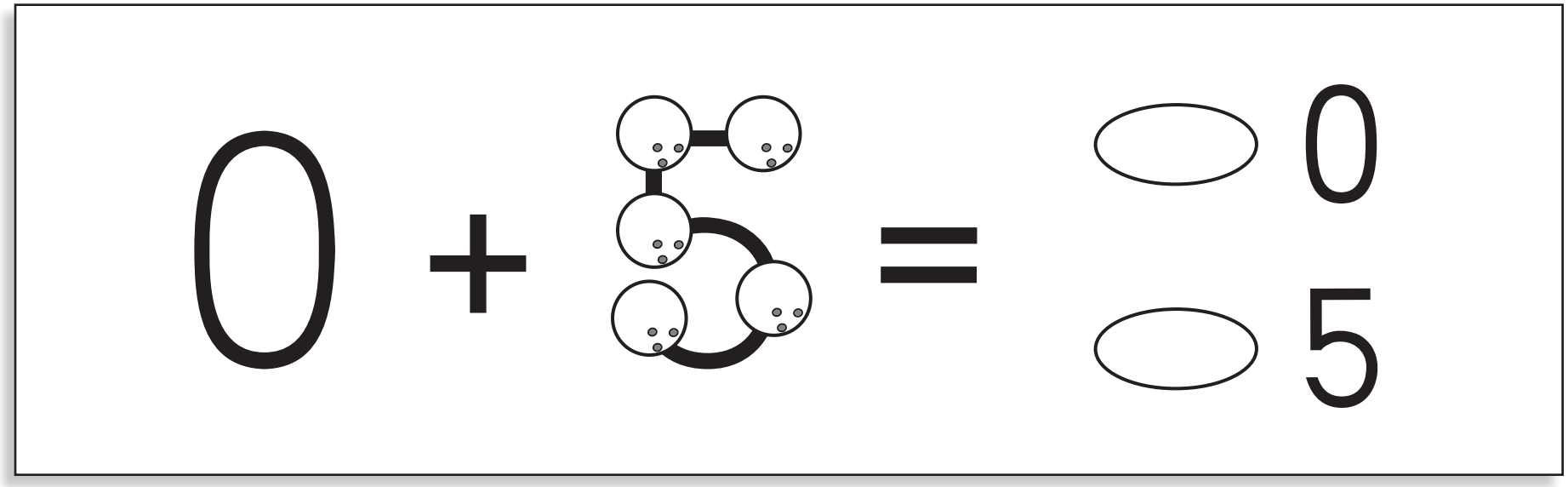

Count the bowling balls on the numbers in the first box. Put a counter on the bubble next to the correct answer.

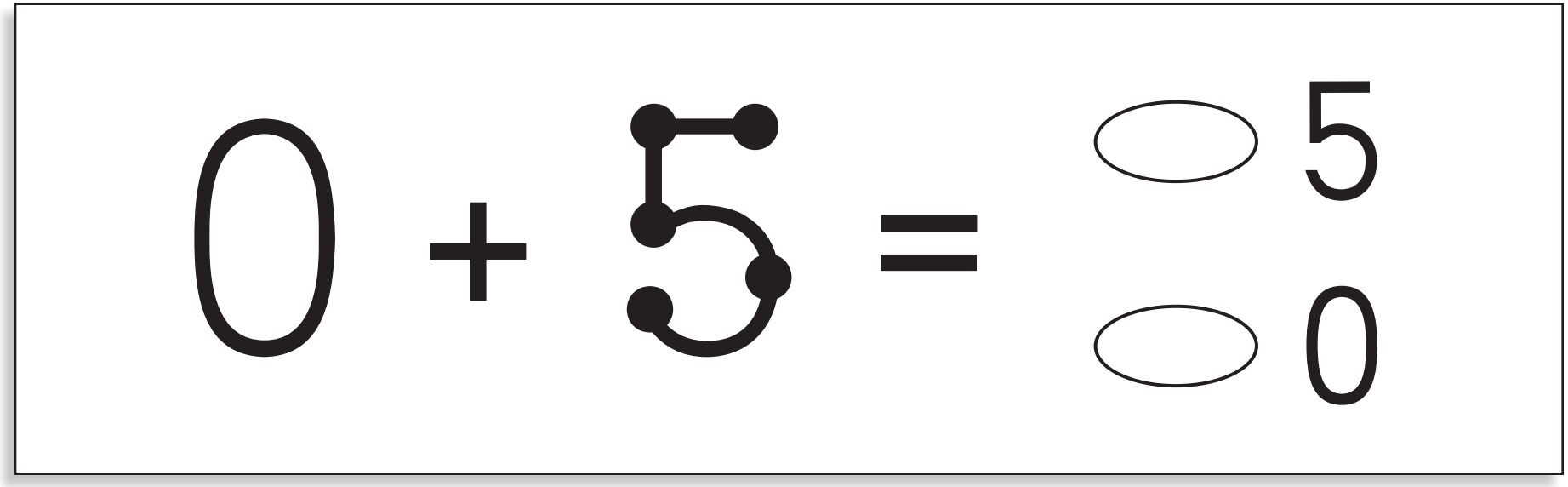

Then touch and count the TouchPoints on the numbers. Place a counter next to the correct answer.

© TouchMath Pre-K Kit

Reproducible