Name _____

There are circles on the **corners** of each **shape** below. Write the number of corners beside each shape.

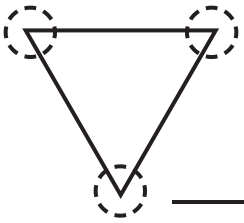

_____ corners

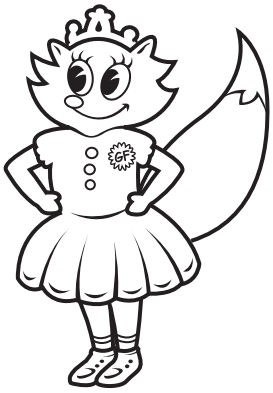

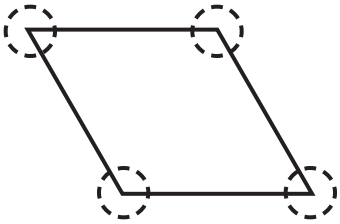

_____ corners

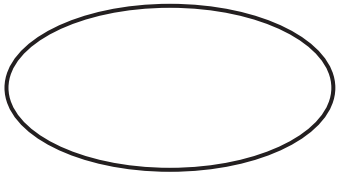

_____ corners

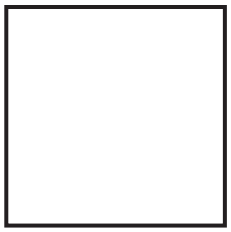

Write the number of **corners** for each **shape**.

I see
4 corners

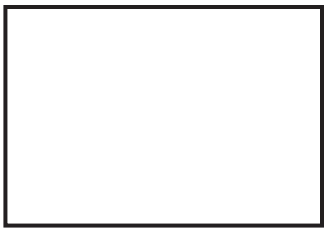

I see
____ corners

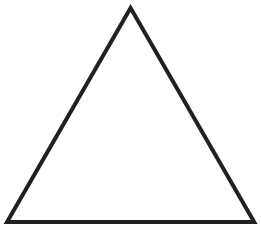

I see
____ corners

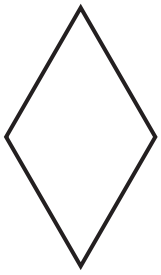

I see
____ corners

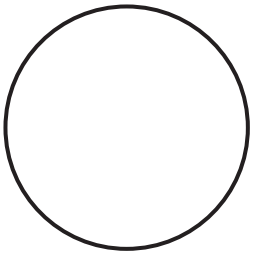

I see
____ corners

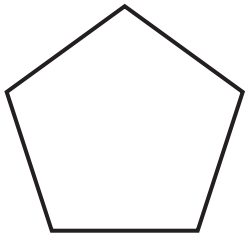

I see
____ corners

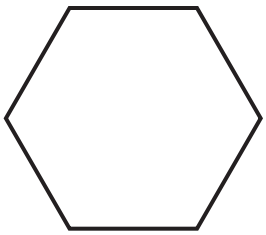

I see
____ corners

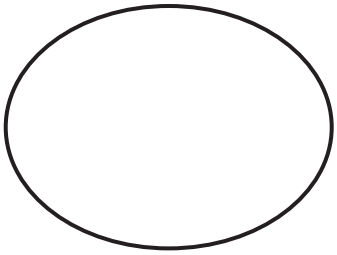

I see
____ corners

Reproducible

Name _____

Read each clue. Then draw the hands on the watch to show **one hour later**.

Skyler looks for acorns for 1 hour.

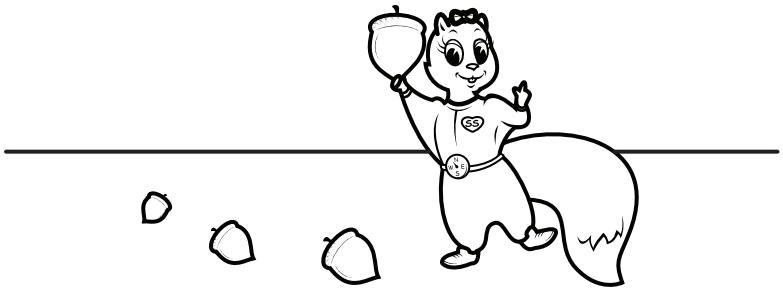

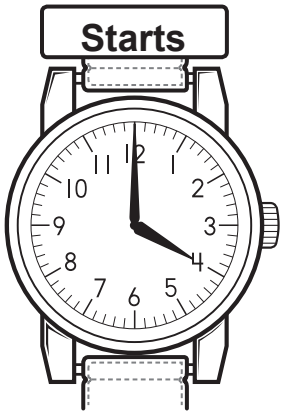

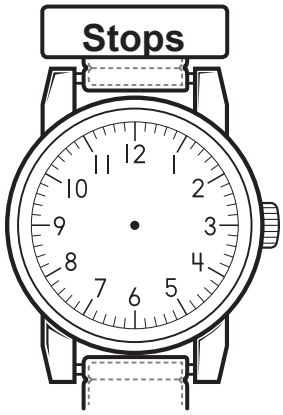

Tom and Tim play a game for 1 hour.

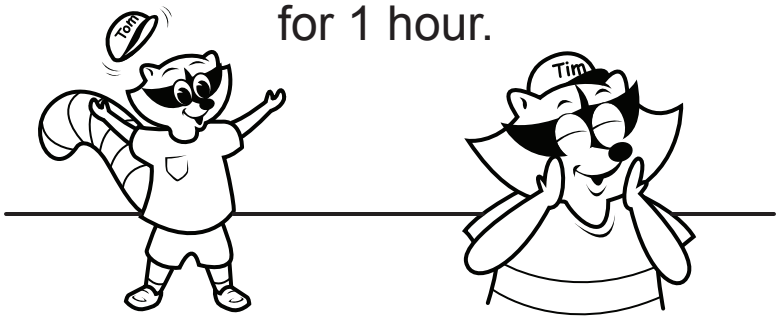

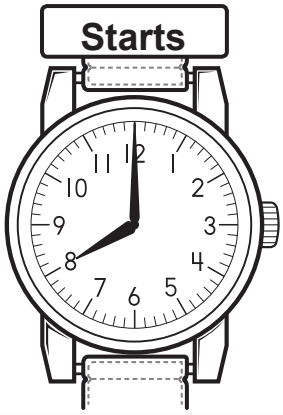

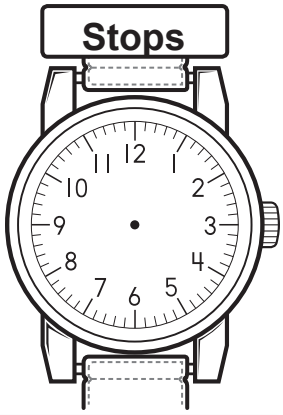

Goldi plays a horn for one hour.

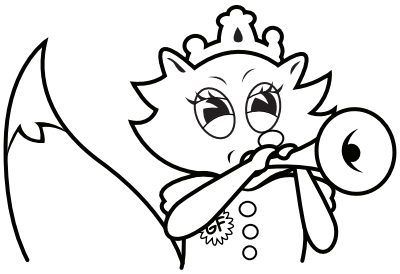

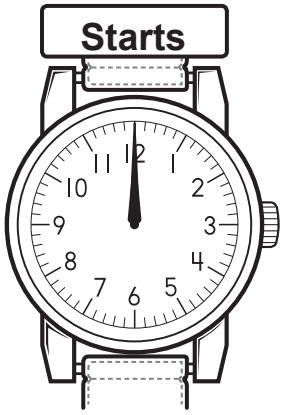

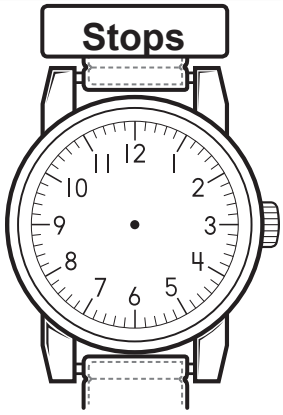

Pete takes a one-hour nap.

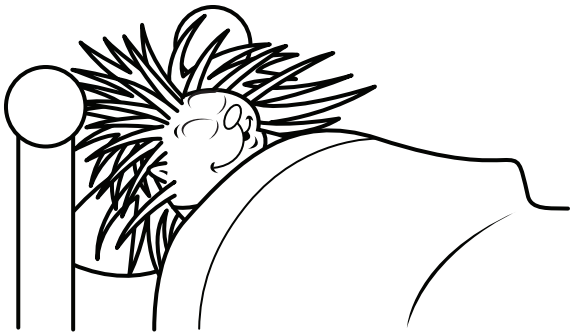

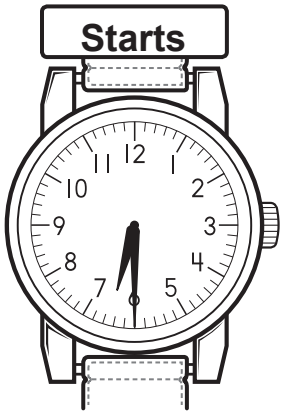

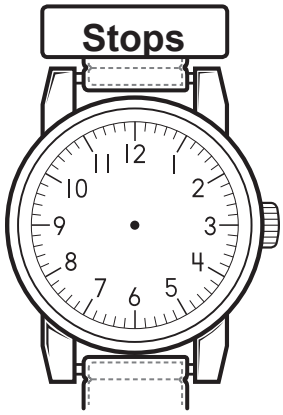

Reproducible