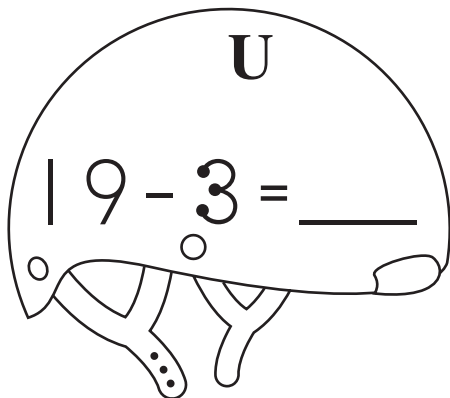
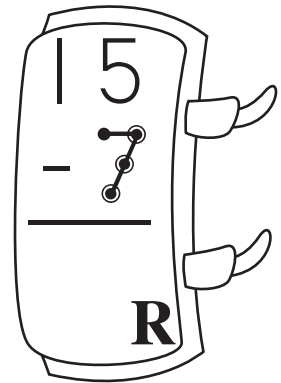

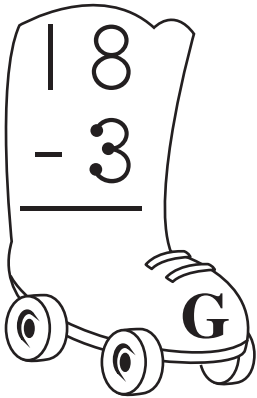
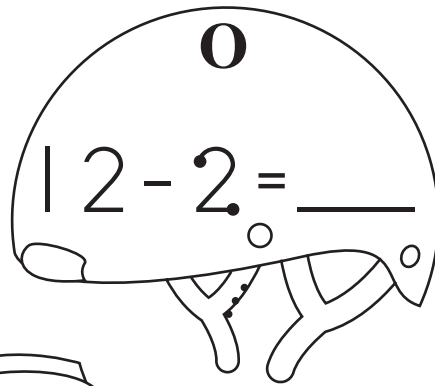

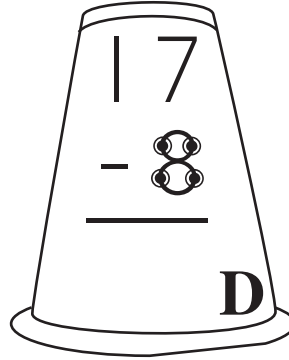
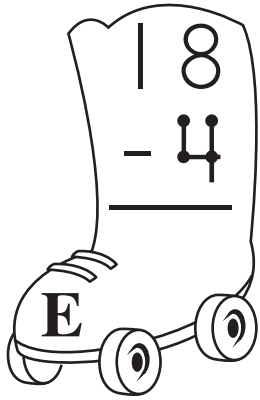


Name \_\_\_\_\_

Solve the **subtraction** problems. Say the top number, then count backward on the TouchPoints of the second numbers. Write the letters on the lines above the matching numbers below to answer the riddle.

What is the hardest thing about learning to roller skate?



- 11   12   14   15   8   10   16   13   9

Name \_\_\_\_\_

Count by 5 to 50, 6 to 60 and 7 to 70 to go through the maze.

