Activity sheet 3

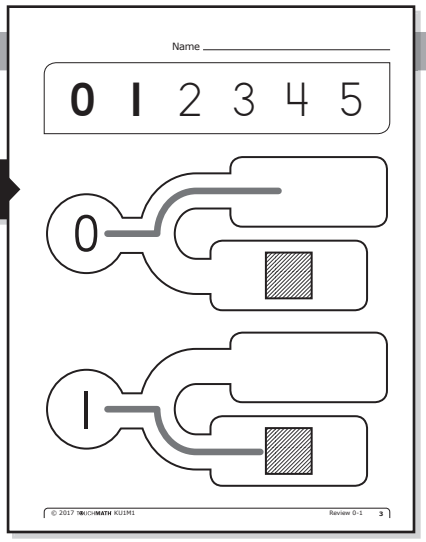

- TouchShapes or counters
- Crayons

CONCRETE | REPRESENTATIONAL

WRITE your name on the line.
TOUCH and SAY each number at the top.
DRAW a ring around and SAY "0."
DRAW a ring around and SAY "1."

PLACE a counter on the shape
in the first picture.
Start at 0. TRACE the path for 0 shapes.

PLACE a counter on the shape
in the second picture.
Start at 1. TRACE the path for 1 shape.

Activity sheet 4

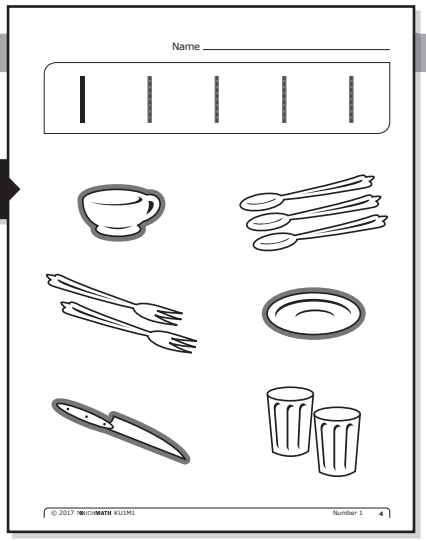

WRITE your name on the line.
TRACE and SAY "1."
TRACE each 1 with dotted lines. SAY 1.

Place 1 counter on each set of 1.
DRAW a ring around and SAY "1."
MOVE the counters off the pictures.

COLOR the sets of 1 yellow.
COLOR the sets that are not 1 green.

ALL STUDENTS

Use the **objects** in the kitchen center.
Show 1 of each **object**. Set the table.
Cook your favorite dinner.
Talk about it.

Name _____

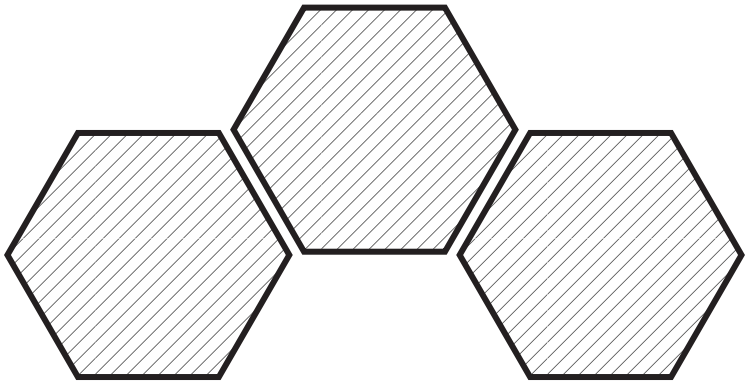

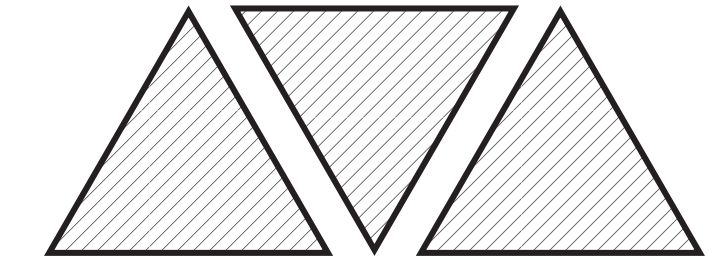

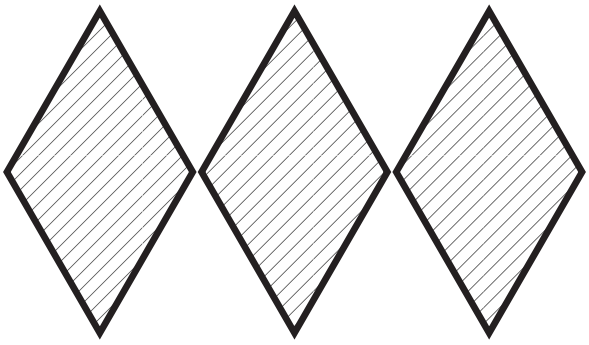

0 1 2 3 4 5

Name _____

1	2	3	4	5
green	red	yellow	blue	brown

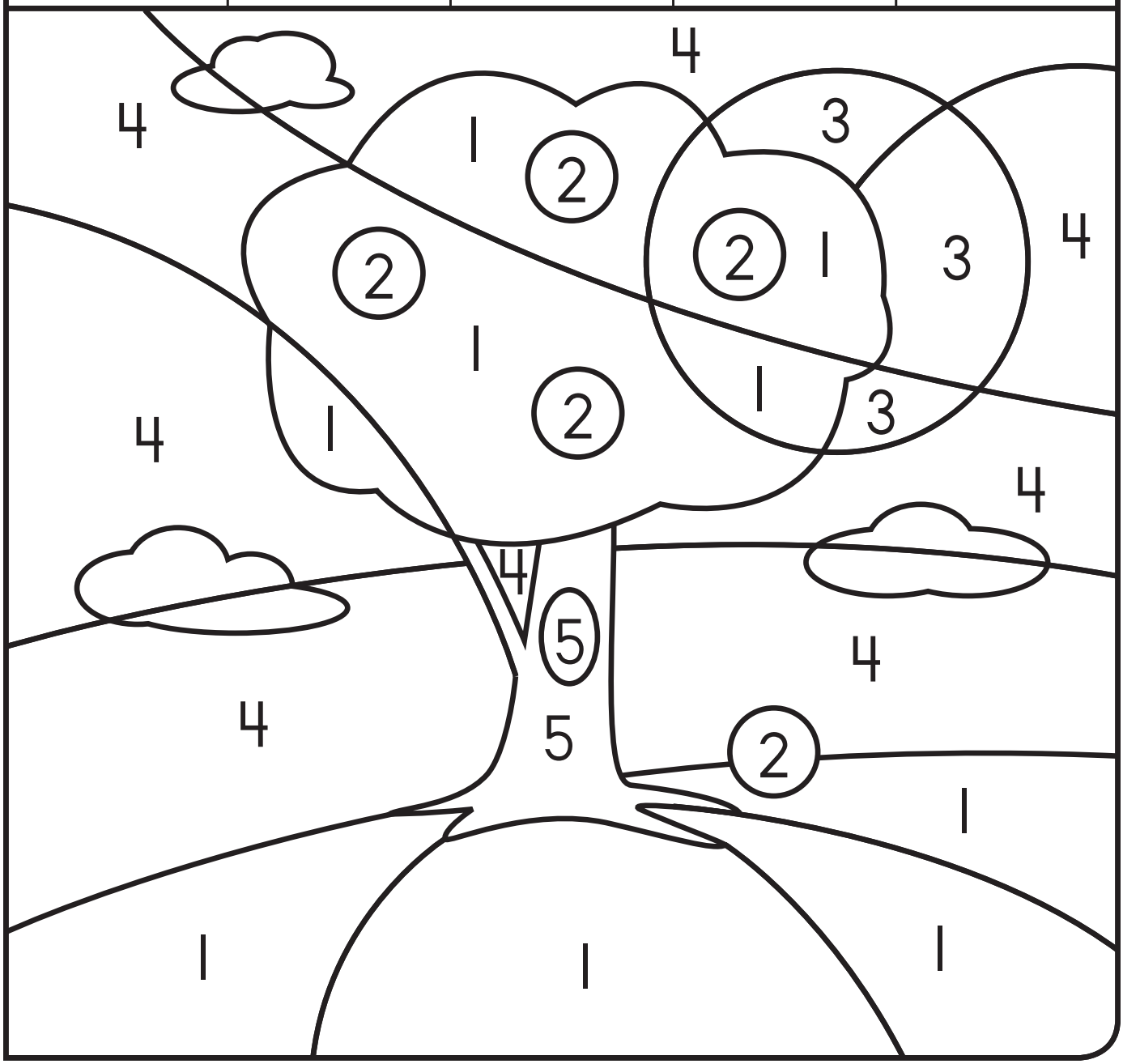

Name _____

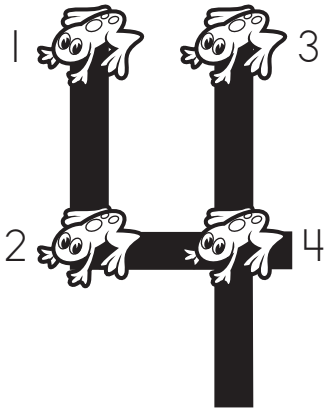

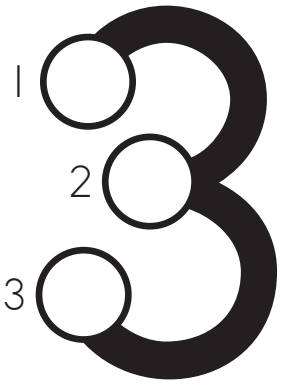

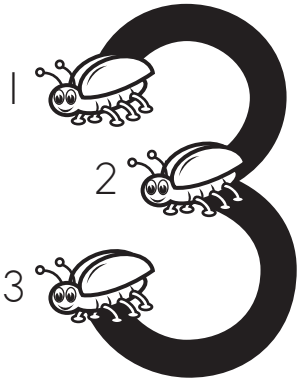

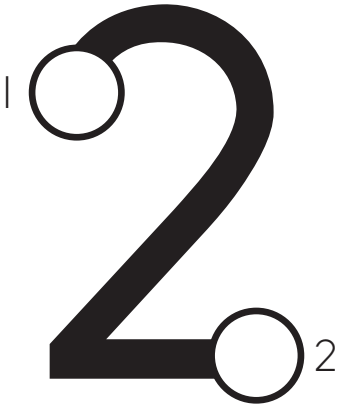

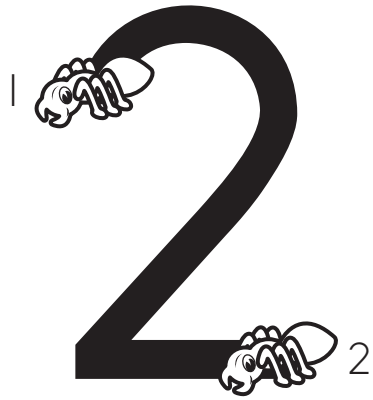

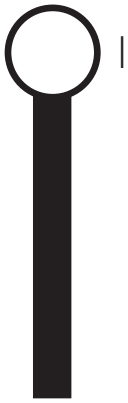

Name _____

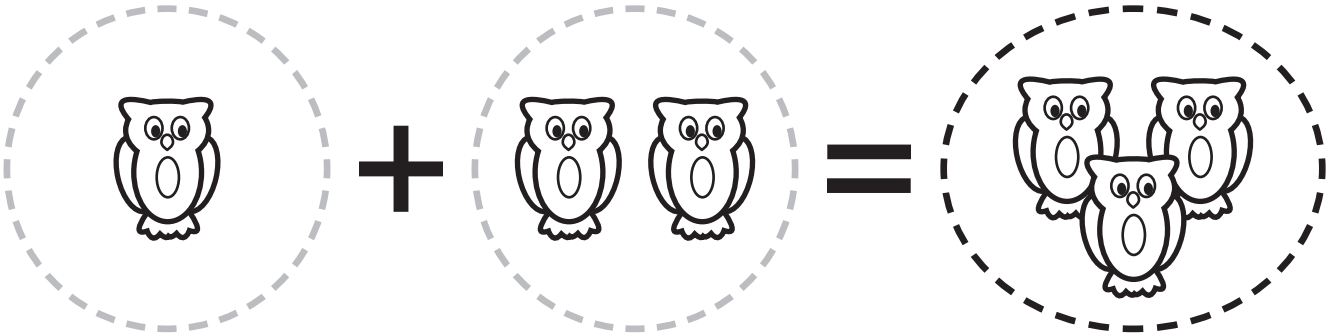

1 + 2 = 3

---

1 + 2 = 3

---

1 + 2 = ___

Name _____

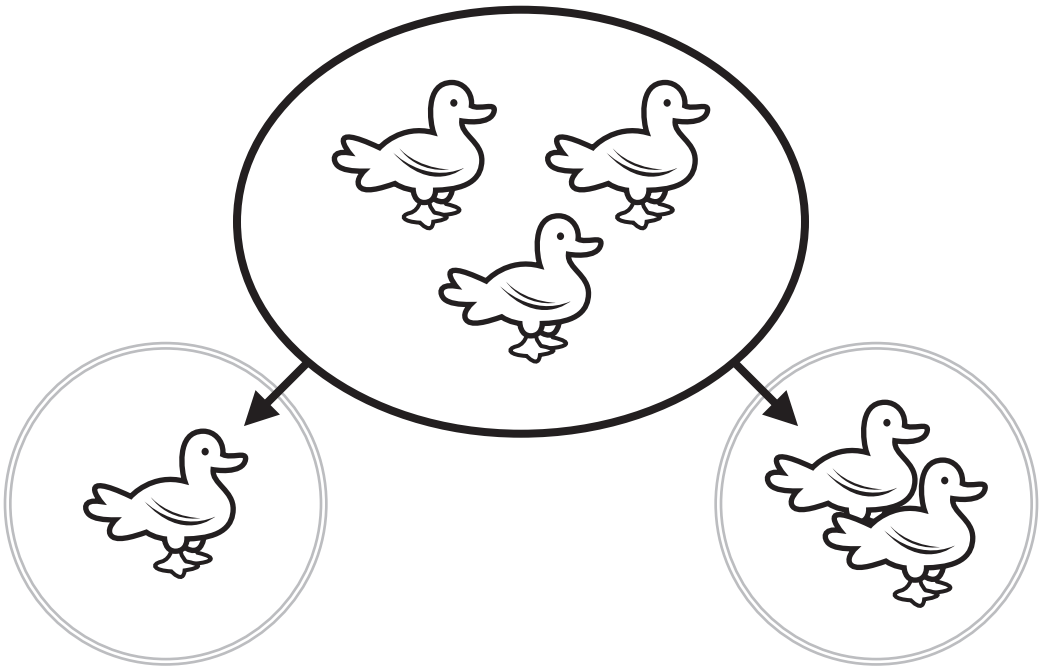

3 s − 1 s = 2 s

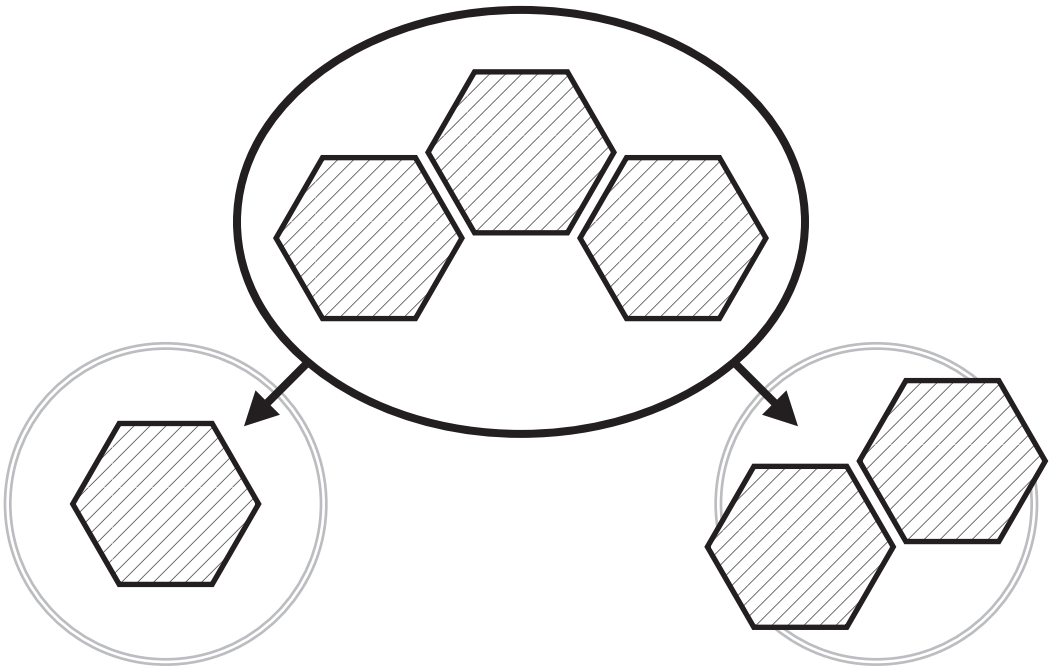

Name _____

0 1 **2** 3 4 5

1 + 2 = 3

3 − 2 = ___

2 + 2 = ___

4 − 2 = ___

© 2017 TOUCHMATH KU1M6