Name _____

tens	ones
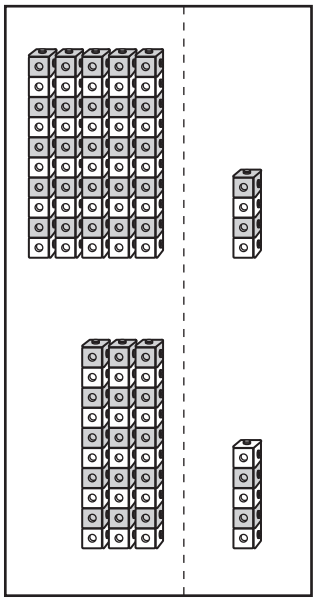	

+

tens	ones

+

tens	ones

tens	ones
3	5

+ 4 2

tens	ones

tens	ones
5	7

+ 4 1

tens	ones

tens	ones
3	7

+ 1 2

tens	ones

tens	ones
3	8

+ 4 1

tens	ones

Laura has 21 (fish). Mike has 24 fish.
How many fish do Laura and Mike have **altogether**?

		+			=	fish

Name _____

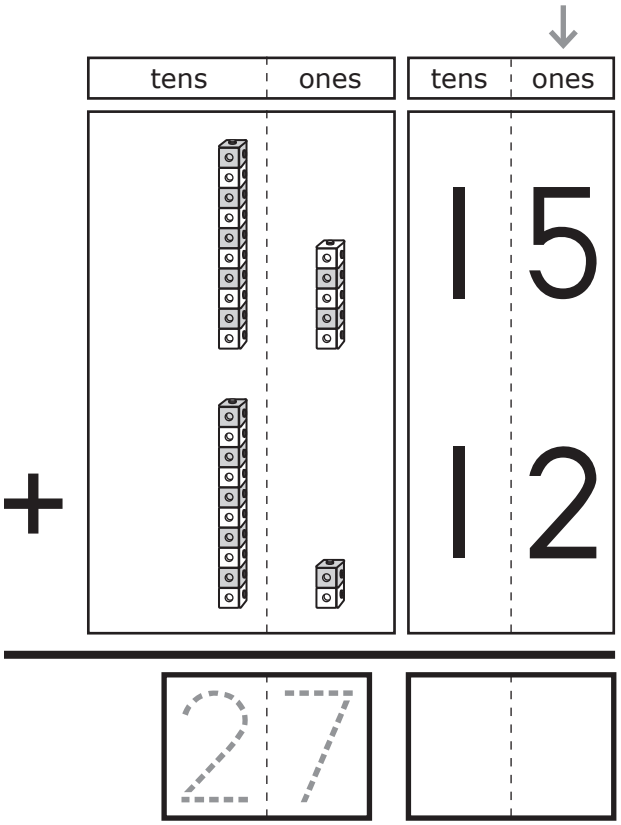

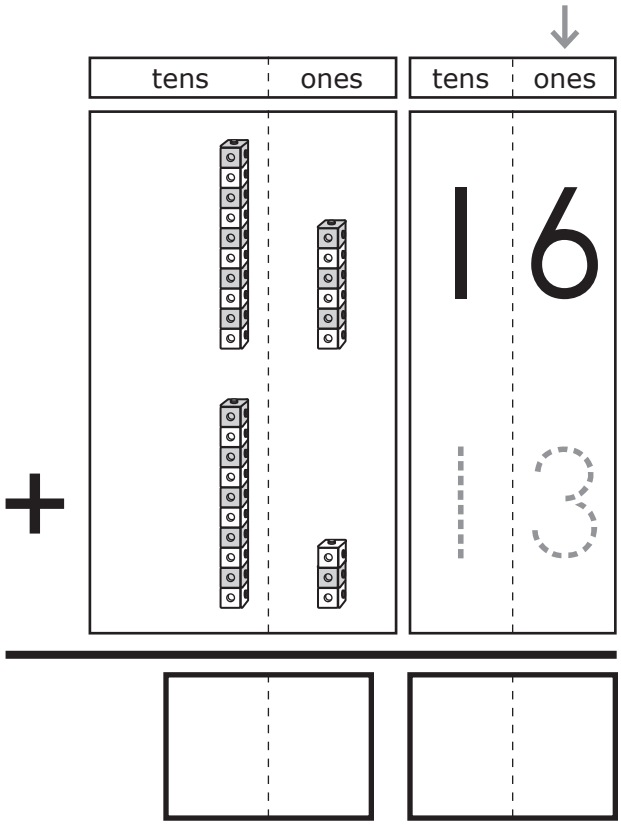

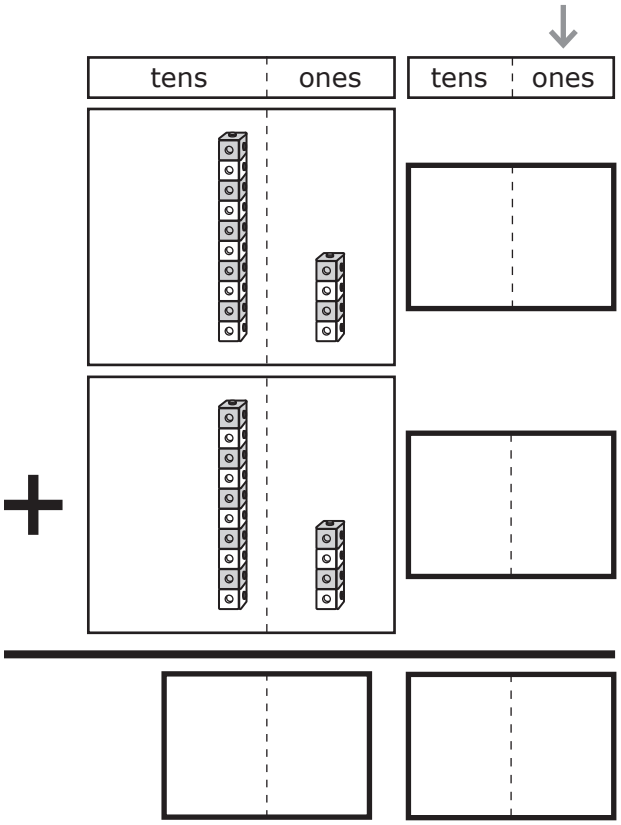

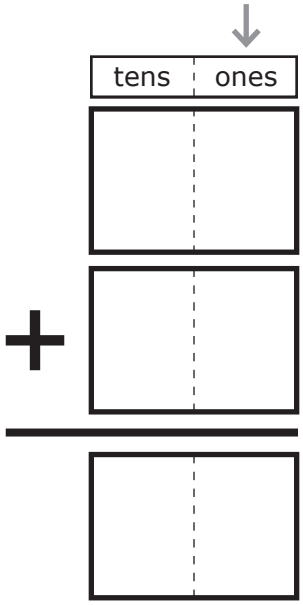

Jan has 12 balls. Ron gives her 16 more balls. How many balls does Jan have **in all**?

balls

Name _____

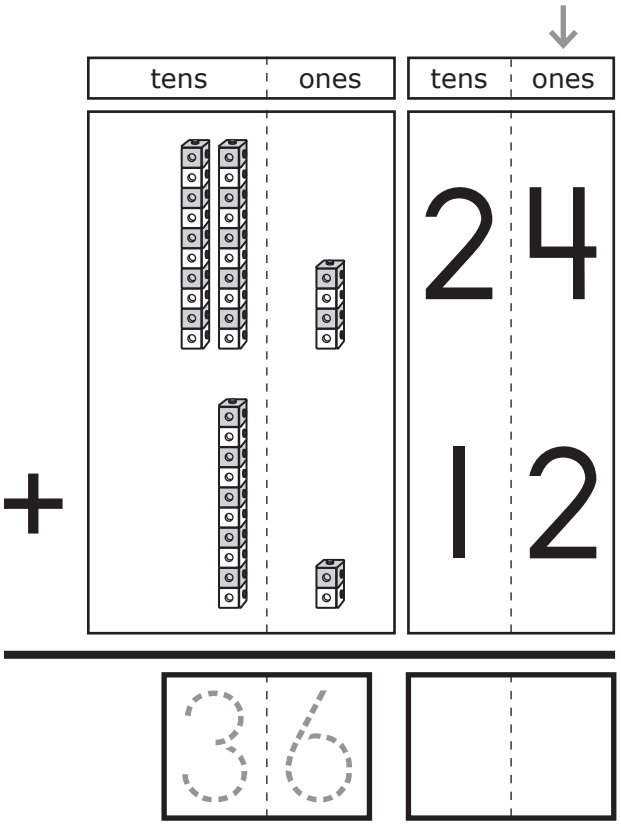

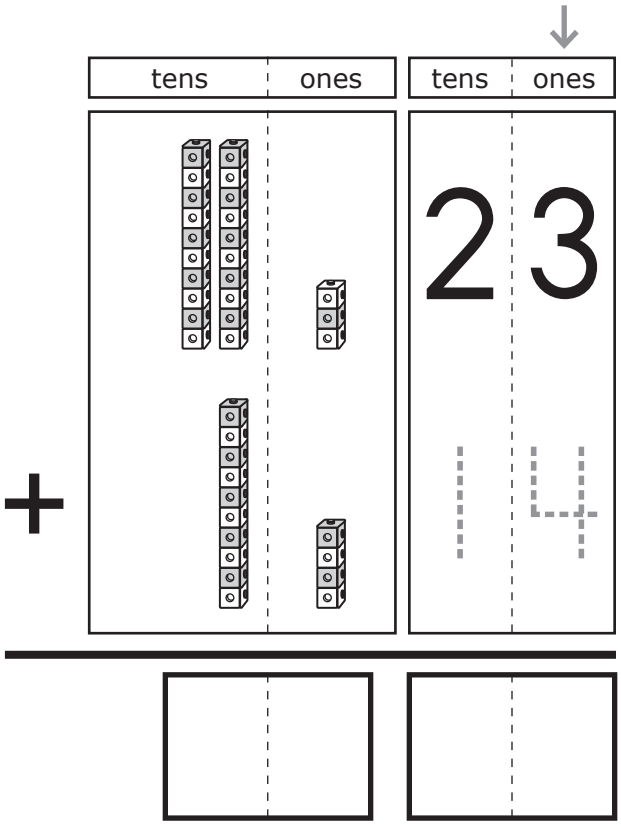

tens
ones
tens
ones
2 4
+ 1 2
3 6

tens
ones
tens
ones
2 3
+ 1 4

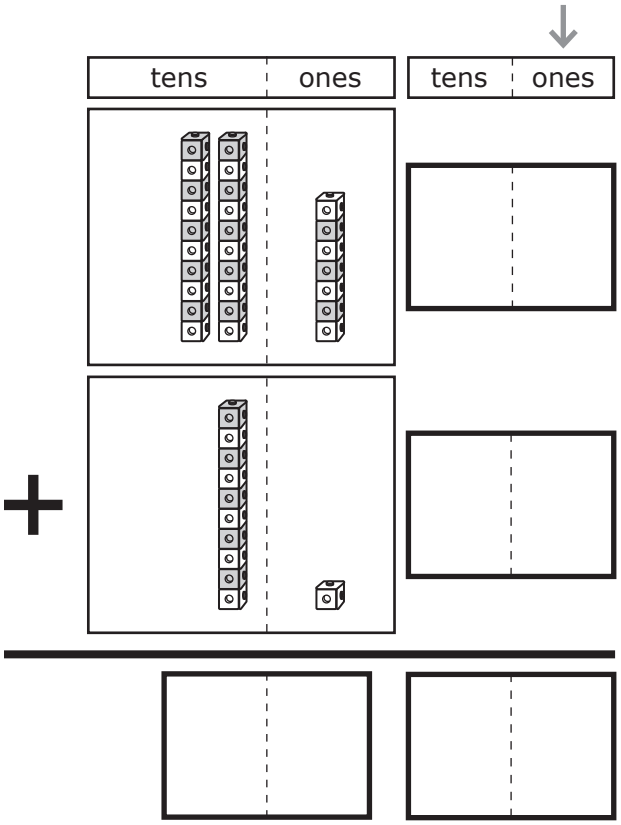
tens
ones
tens
ones
+

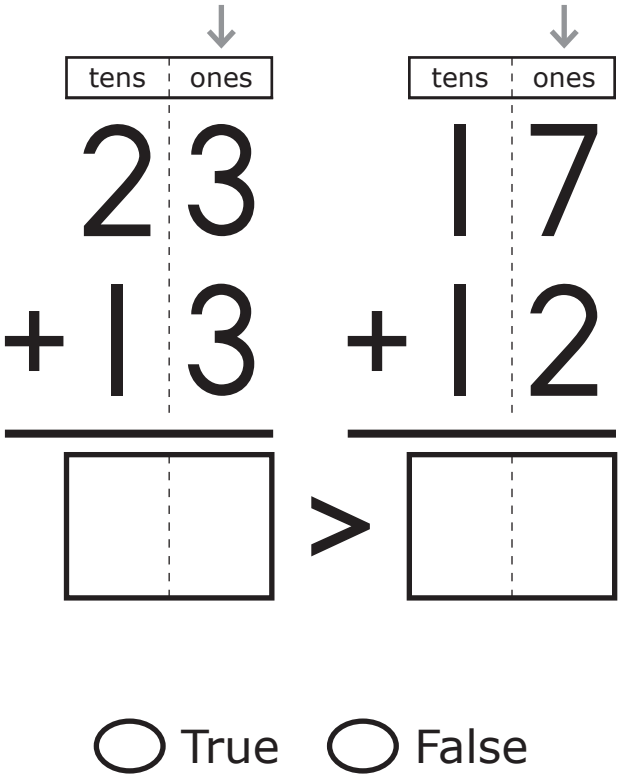
tens
ones
2 3
+ 1 3
tens
ones
1 7
+ 1 2
>
True
False

Name _____

tens	ones	tens	ones
		2	6
+		2	3
4	9		

tens	ones	tens	ones
		2	4
+		2	4

tens	ones	tens	ones
+			

Loo has 23 nuts. Kwan gives Loo 24 more nuts. How many nuts does Loo have **altogether**?

tens	ones
+	

nuts

Name _____

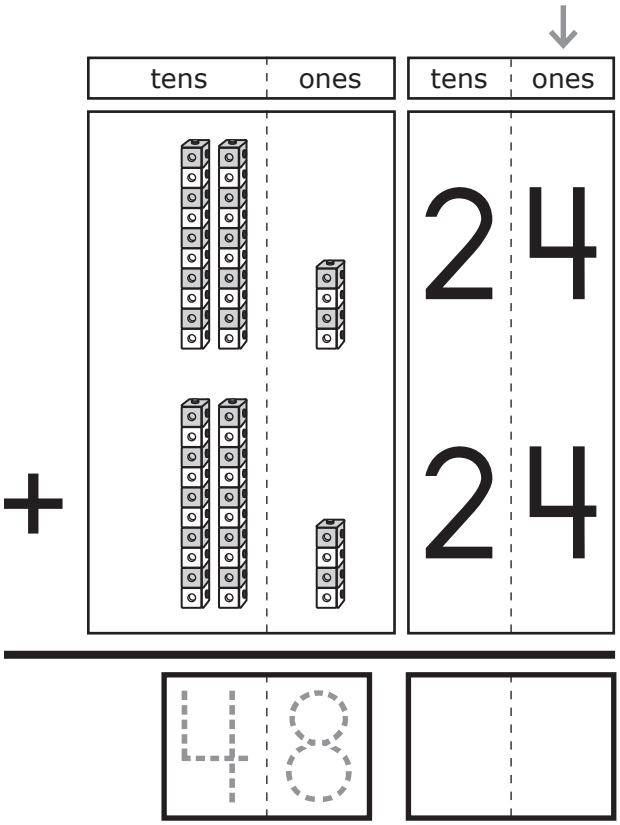

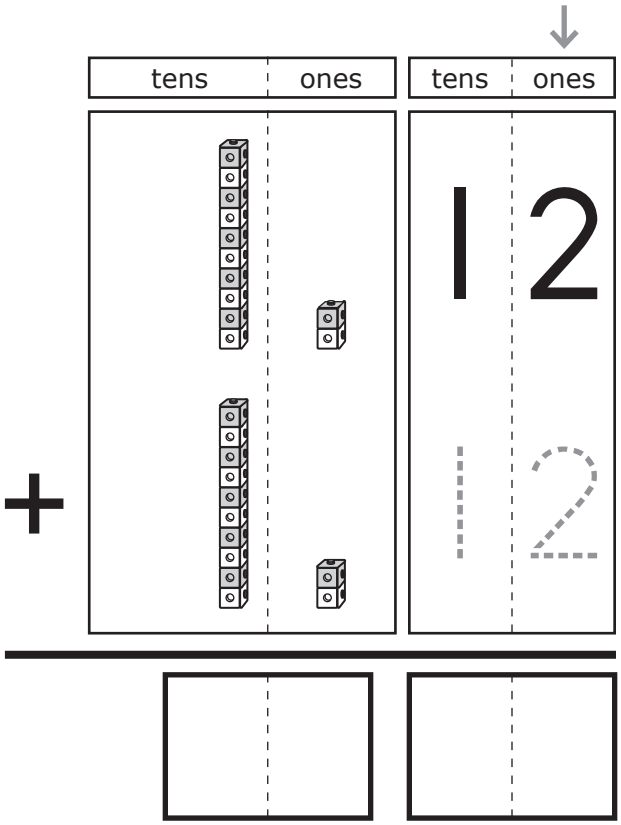

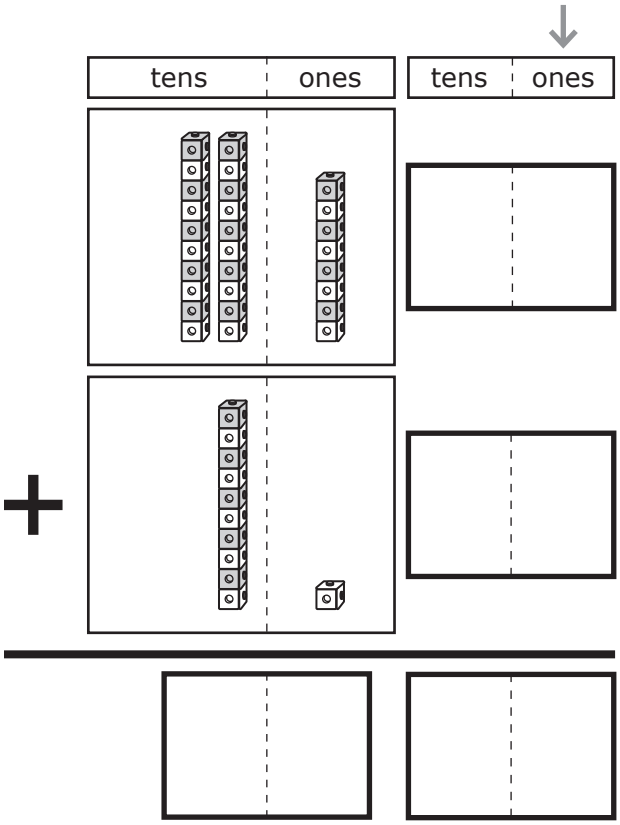

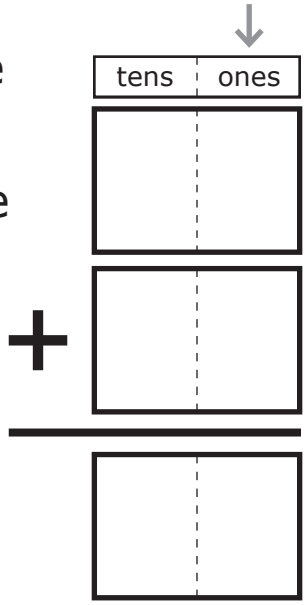

24 beans are in a bag. Len puts 15 more beans in the bag. What is the **total** number of beans in the bag?

beans

Name _____

	tens	ones	tens	ones
			1	4
+			1	1
	2	5		

	tens	ones	tens	ones
			1	5
+			1	2

	tens	ones	tens	ones
+				

Sam hit the ball 15 times. Kip hit the ball 11 times. How many times did the ball get hit **altogether**?

	tens	ones
+		

times

Name _____

tens	ones	tens	ones
		2	5
+		1	3
3	8		

tens	ones	tens	ones
		2	7
+		1	2

tens	ones	tens	ones
+			

24 cats are in the (barn).
13 cats are in the (grass).
How many cats are there **in all**?

tens	ones
+	

cats

Name _____

tens	ones	tens	ones
		2	3
+		2	3
4	6		

tens	ones	tens	ones
		2	5
+		2	4

tens	ones	tens	ones
+			

tens	ones	tens	ones
1	6	1	4
+ 2	2	+ 1	3
		=	

○ True ○ False

Name _____

	tens	ones	tens	ones
			2	4
+			1	3
	3	7		

	tens	ones	tens	ones
			2	5
+			2	2

	tens	ones	tens	ones
+				

tens	ones		tens	ones
1	3		2	4
+ 1	3		+ 1	2

Name _____

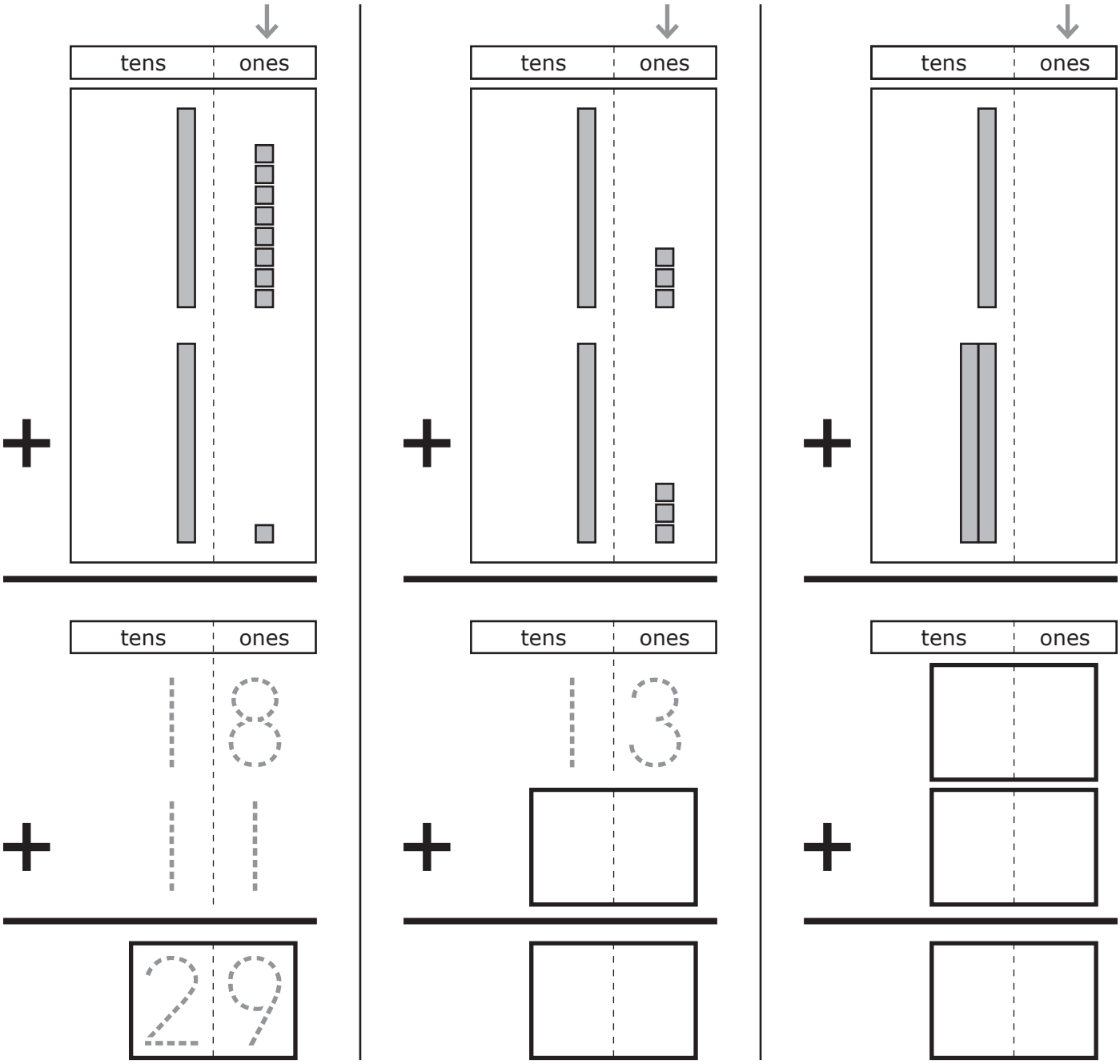

24 + 3 ☐ 13 + 14

Name _____

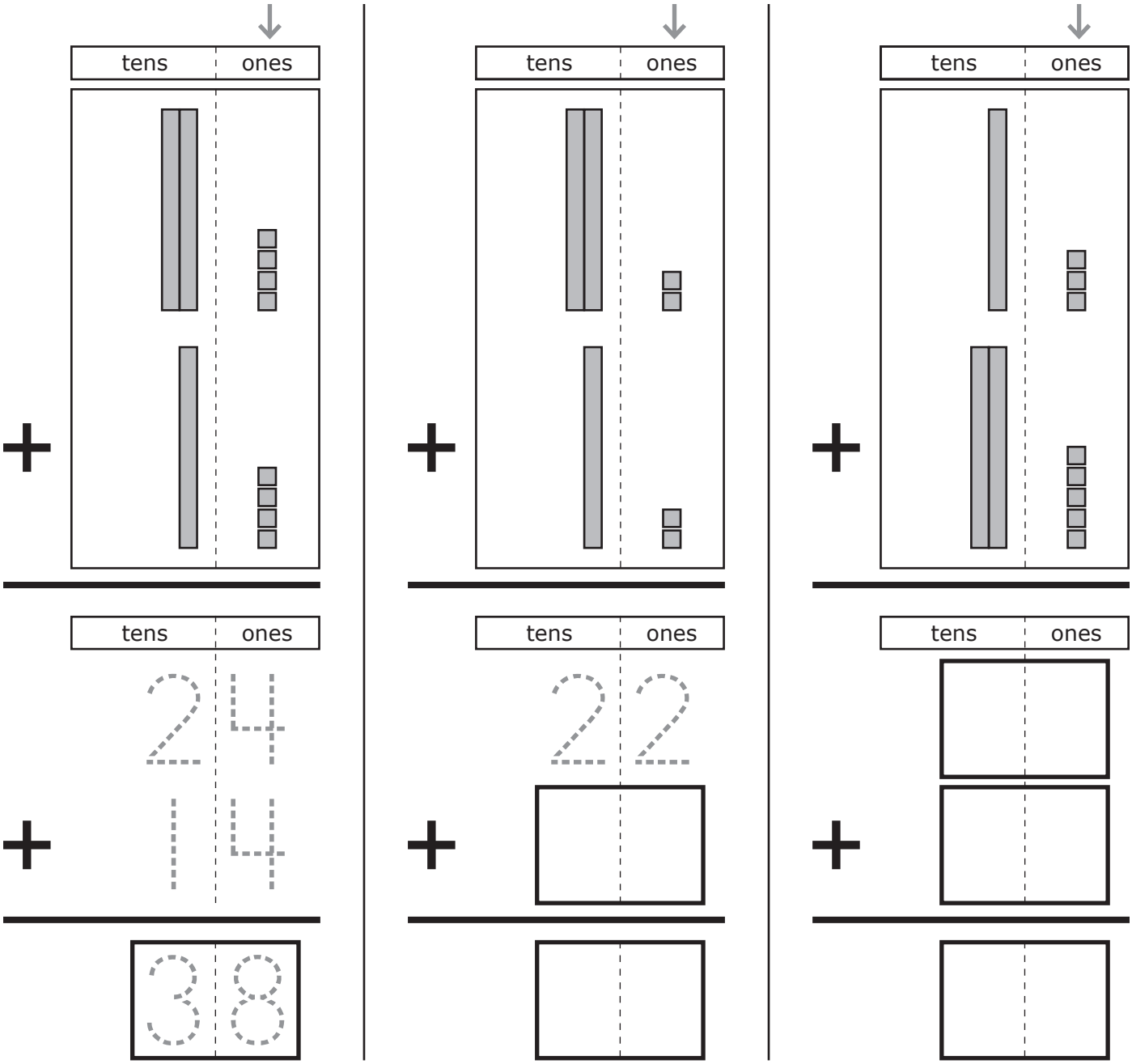

We have p.e. for 20 (minutes). We have art for 15 minutes. How much time do we have for p.e. and art?

_____ + _____ = _____ minutes

Name _____

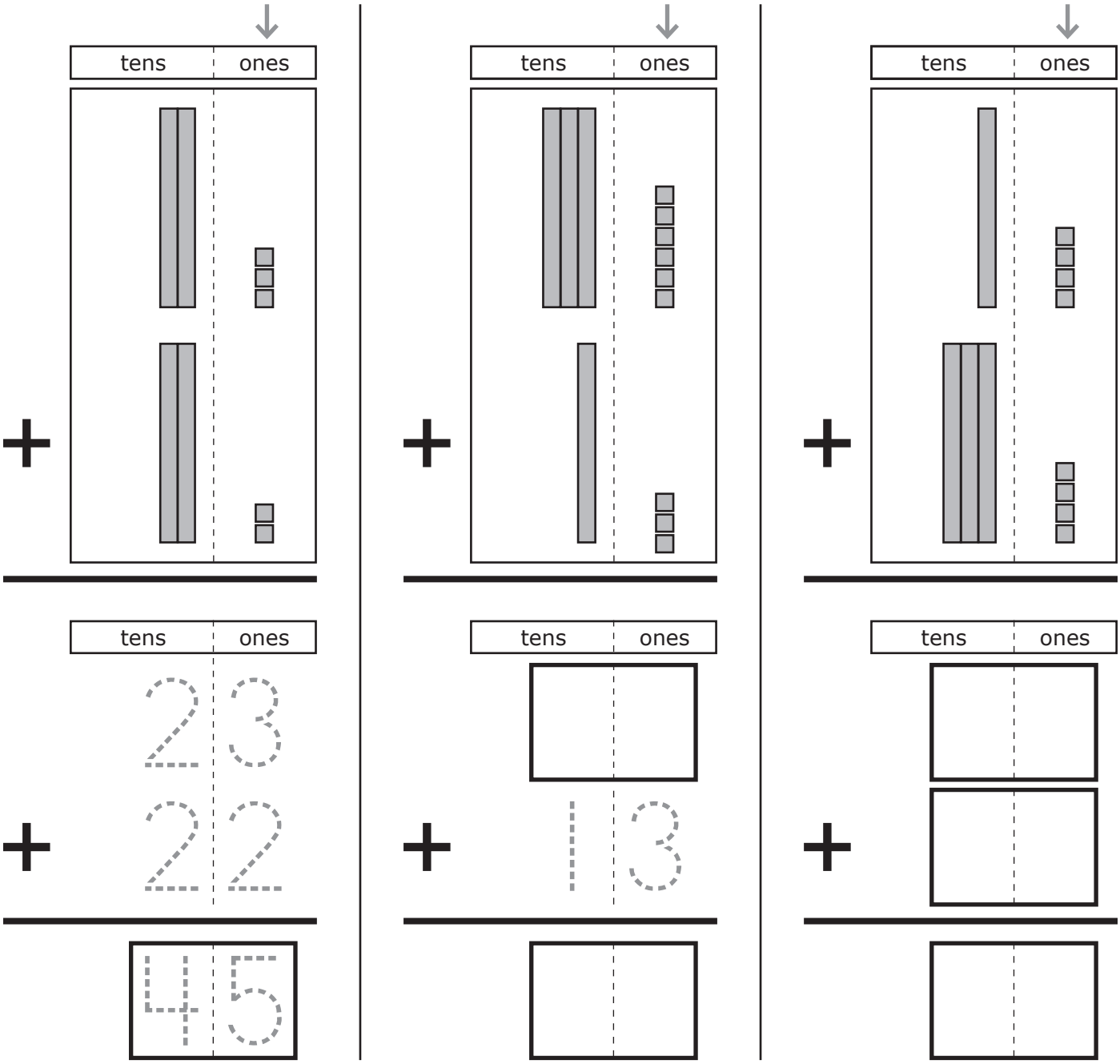

31 + 17 ☐ 28 + 11

Name _____

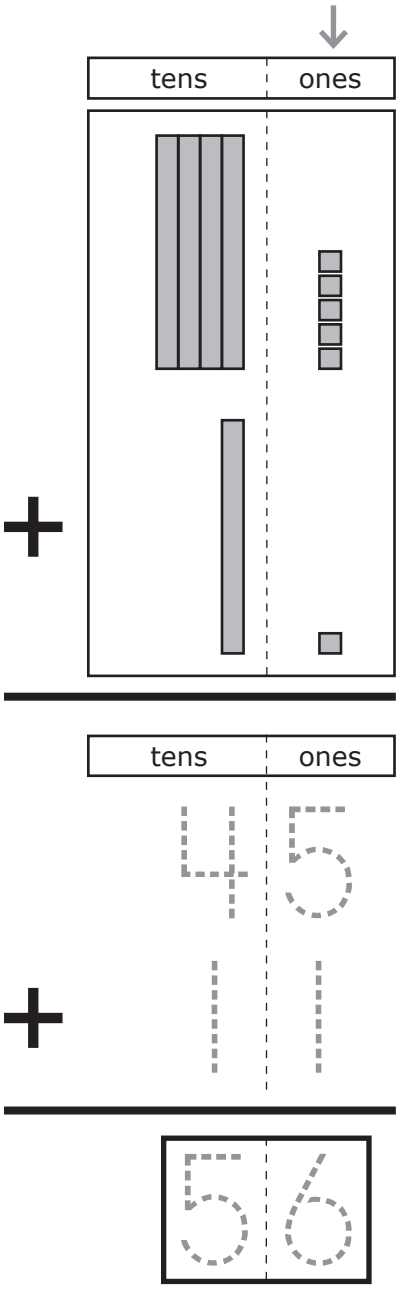

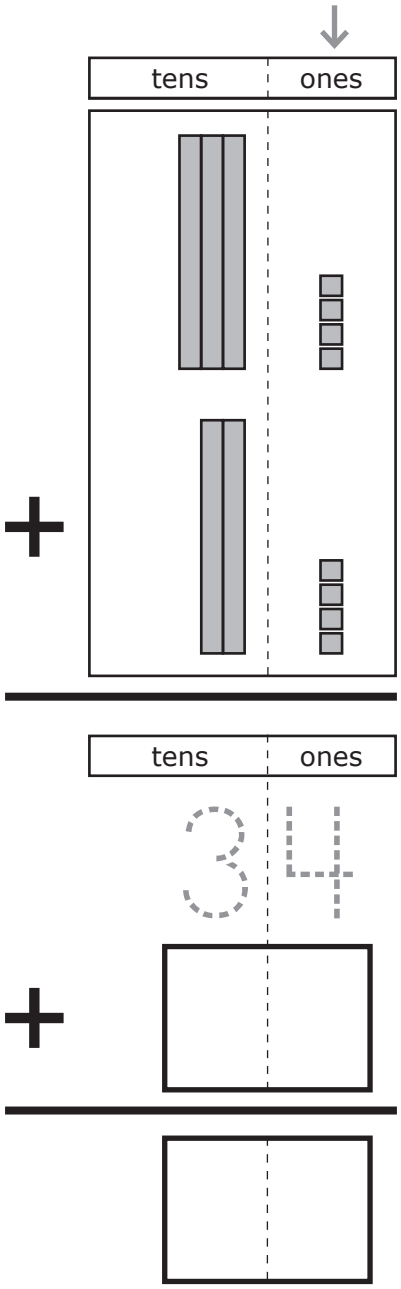

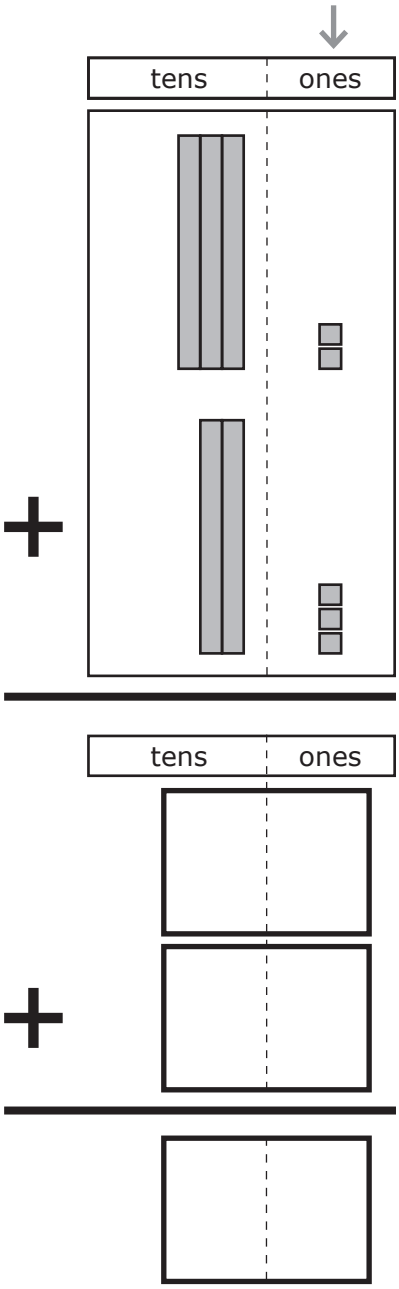

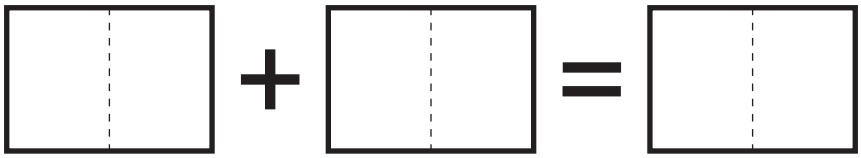

We go to (art) for 25 minutes. We go to (music) for 30 minutes. How much time do we have for art and music?

minutes

Name _____

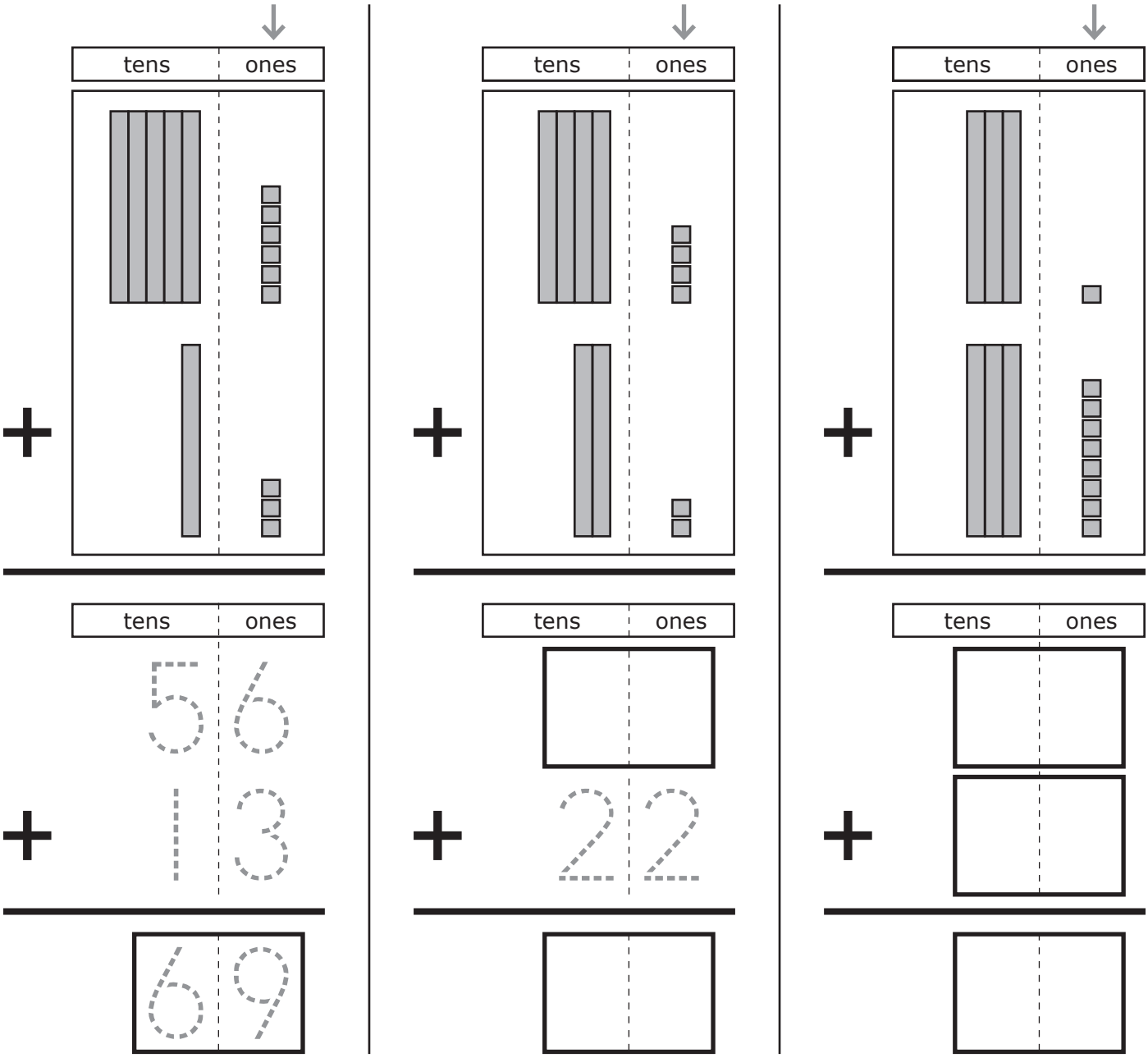

45 + 21 ☐ 35 + 33

Name _____

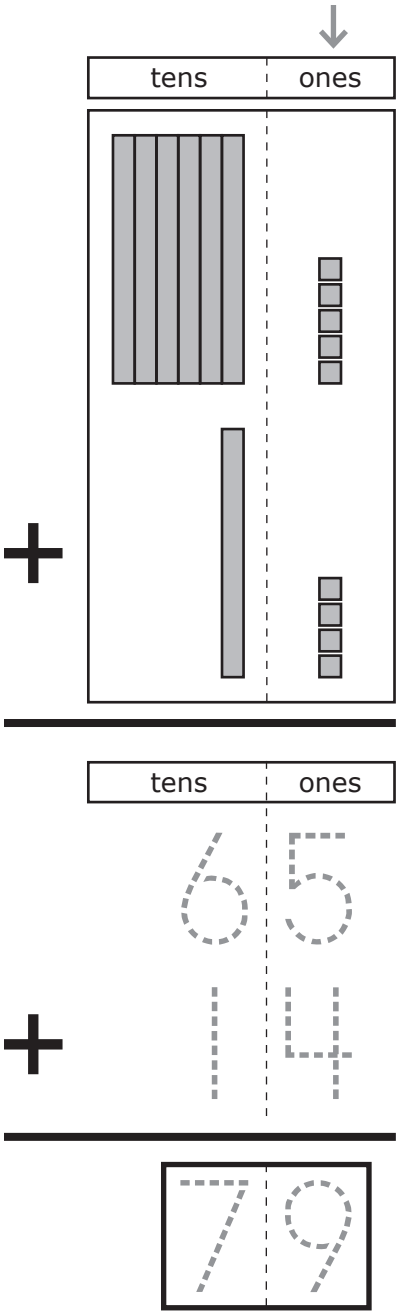

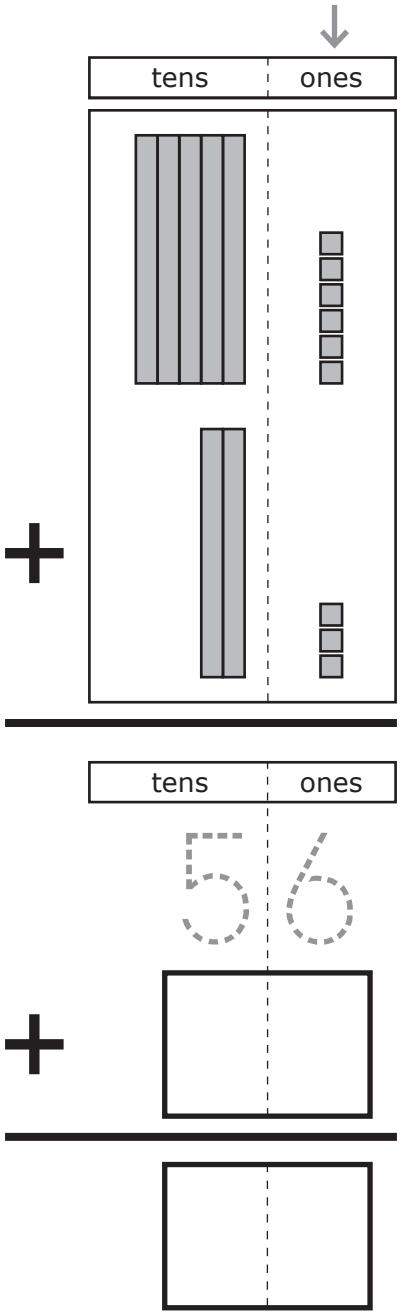

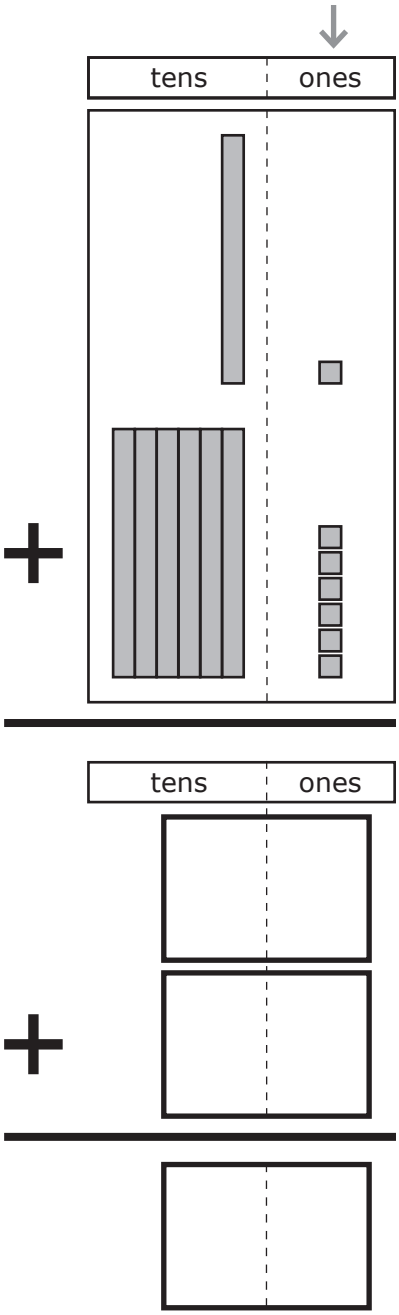

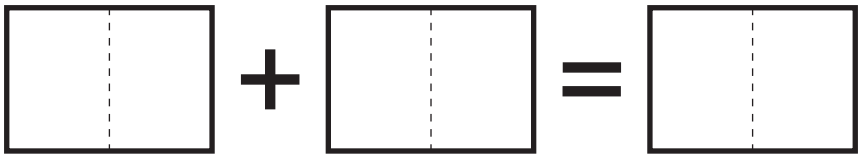

We have (library) for 25 minutes. We then have 50 minutes to read. How much time do we have to be in the library and read?

minutes

Name _____

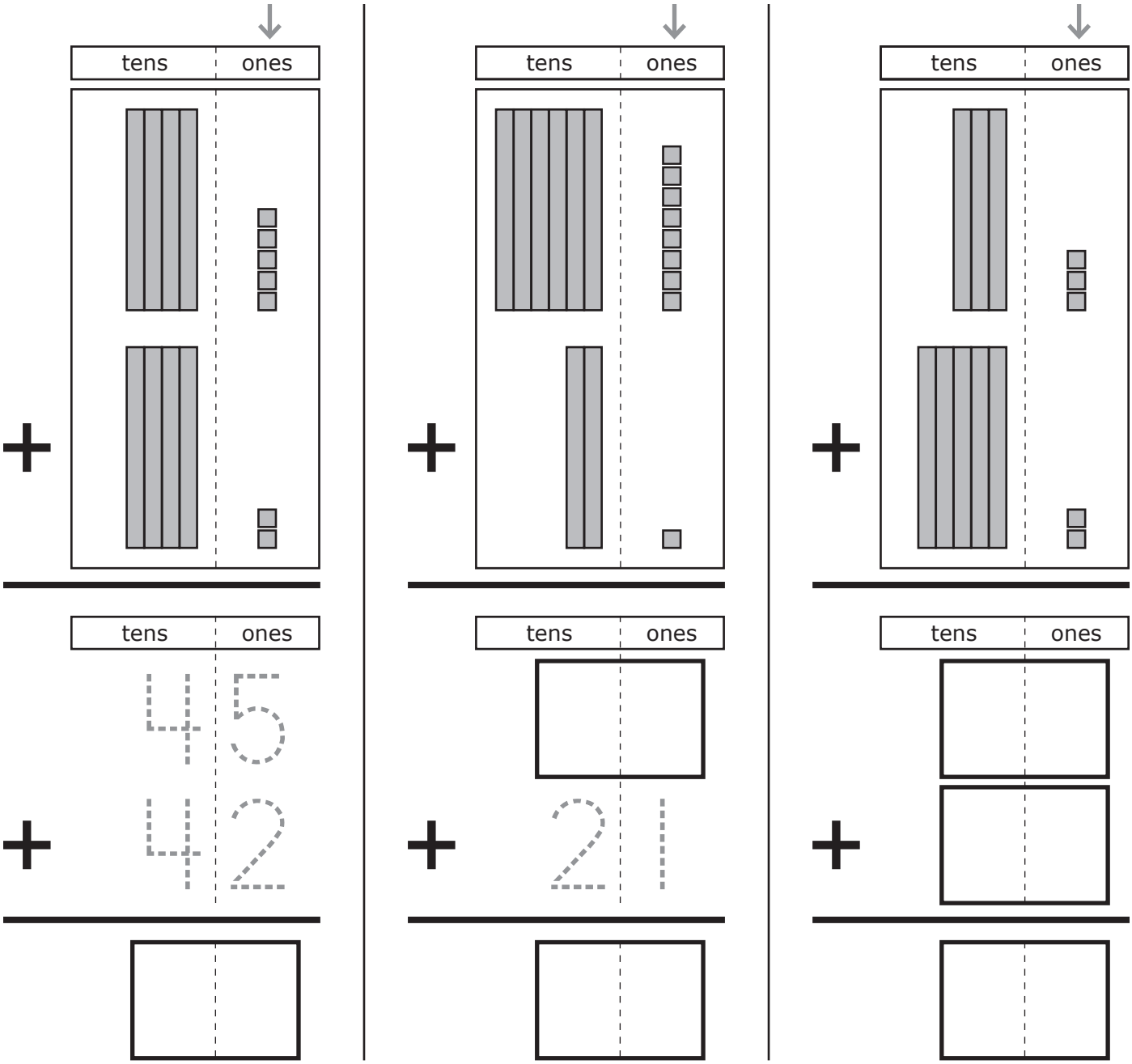

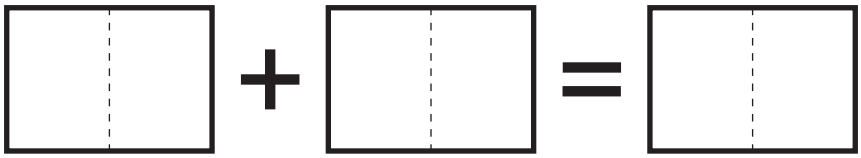

I (jump rope) 36 times on one day. I jump rope 42 times on another day. How many times do I jump rope on the two days?

times

Name _____

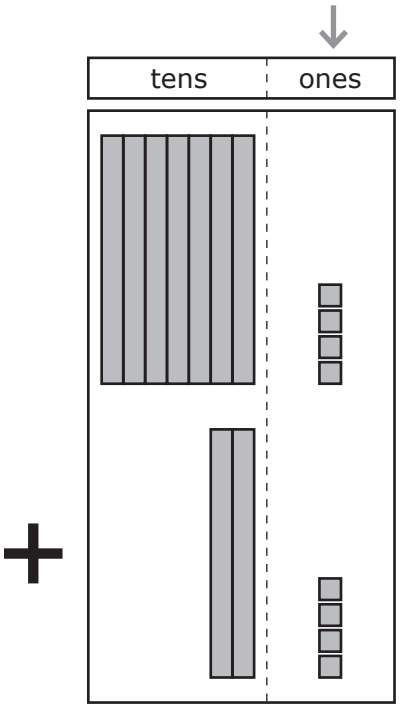

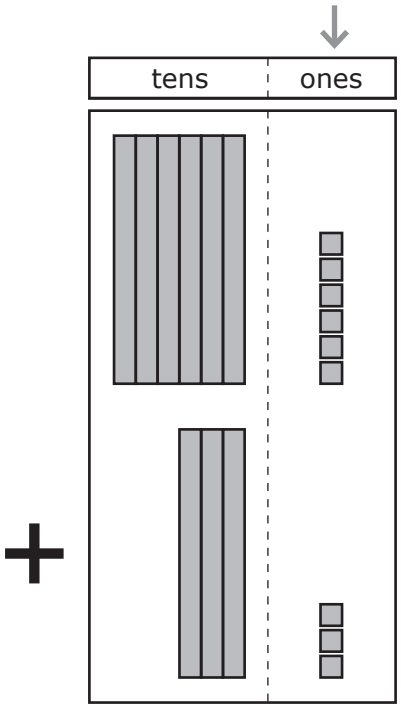

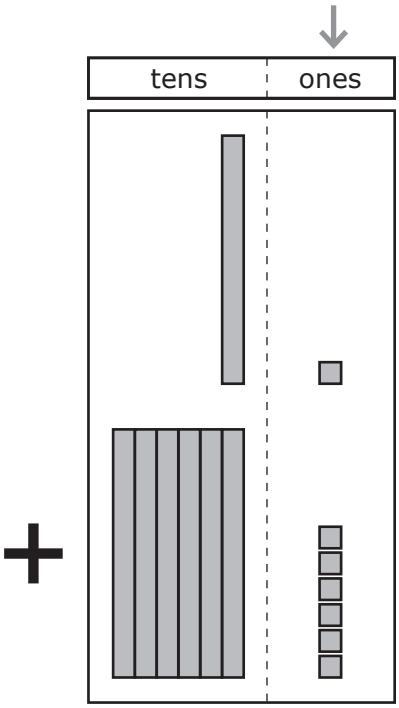

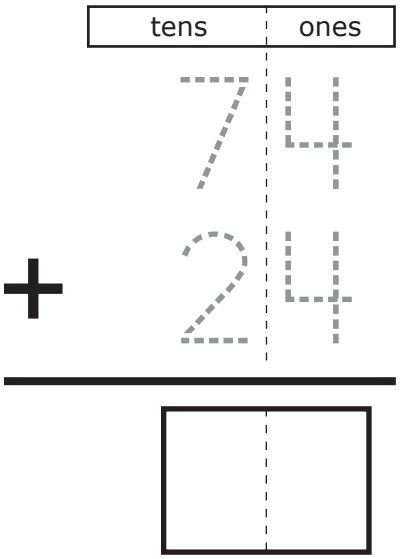

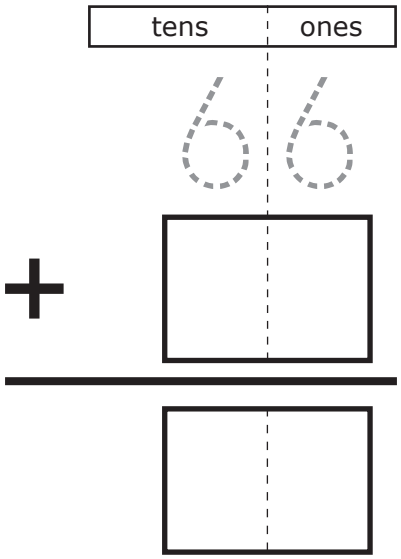

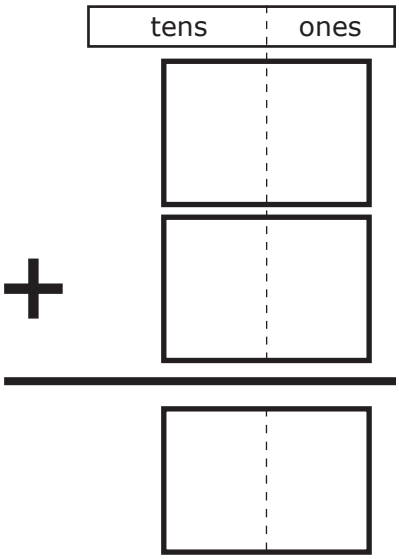

83 + 14 ☐ 38 + 41

Name _____

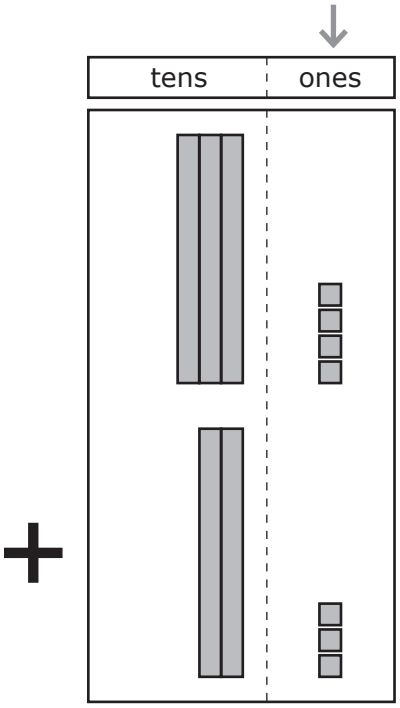

+

75

◯ True
◯ False

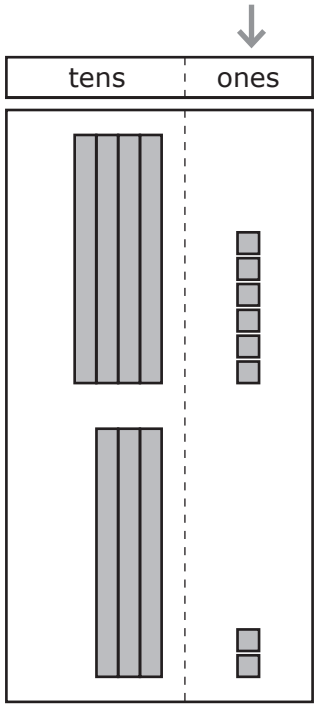

+

87

◯ True
◯ False

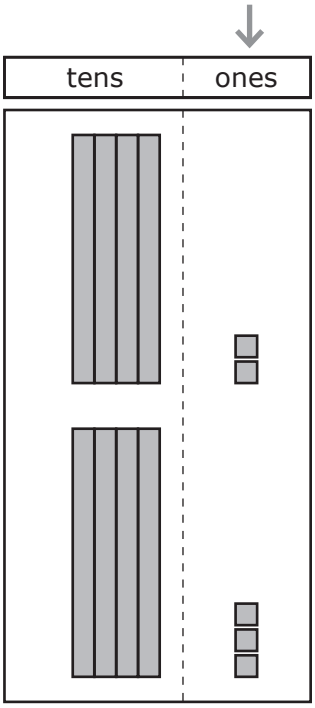

+

85

◯ True
◯ False

tens	ones
2	8
+4	0

=

tens	ones
3	4
+3	4

◯ True
◯ False

Name _____

Lyn made 15 blue hats. She also made 41 red hats.
How many hats did Lyn make **in all**?

[ ] + [ ] = [ ] hats

tens	ones
3	3
+ 5	1

tens	ones
3	5
+ 3	3

tens	ones
6	3
+ 1	1

tens	ones
4	2
+ 1	5

tens	ones
7	4
+ 1	5

tens	ones
3	6
+ 2	2

Name _____

tens	ones
2	2
+ 2	1

tens	ones
1	5
+ 3	1

tens	ones
2	4
+ 1	1

44 + 44 ☐ 33 + 33

tens	ones
8	2
+ 1	1

tens	ones
6	0
+ 1	8

tens	ones
3	4
+ 1	3

Name _____

tens	ones
7	0
+ 1	3

tens	ones
1	1
+ 5	3

tens	ones
4	5
+ 1	1

tens	ones
3	2
+ 2	5

tens	ones
2	3
+ 4	2

tens	ones
2	8
+ 1	1

Chang has 24 toy 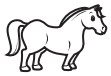 (horses). If Chang gets 13 more horses, how many toy horses will he have **altogether**?

☐ + ☐ = ☐ horses

Name _____

$$57 + 21 \square 71 + 12$$

tens	ones
2	2
+ 3	1

tens	ones
8	4
+ 1	5

tens	ones
8	0
+ 1	5

tens	ones
6	4
+ 1	2

tens	ones
4	2
+ 2	2

tens	ones
6	7
+ 1	1

Name _____

tens	ones
8	7
+ 1	1

tens	ones
7	0
+ 1	7

tens	ones
1	7
+ 2	1

Zita goes on 15 (circus) rides. Nita goes on 33 circus rides. What is the **total** number of rides the girls go on?

[ ] + [ ] = [ ] rides

tens	ones
5	1
+ 2	4

tens	ones
2	8
+ 4	1

tens	ones
4	5
+ 1	3

Name _____

74 +23	76	44 +44
43 +33	97	51 +25
57 +12	88	66 +31
65 +23	69	44 +25

Name _____

tens	ones
+	

tens	ones
+	

tens	ones
5	2
+ 4	5

tens	ones
8	0
+ 1	2

tens	ones
3	4
+ 6	5

tens	ones
7	0
+ 2	0

Tom and Sam each read 42 pages in a book.
How many pages in **total** did Tom and Sam read?

[ ] + [ ] = [ ] pages